PROVERTO
Educational Publishers • Opvoedkundige Uitgewers

free study guide

www.proverto.co.za

Guiding the leaders of tomorrow

2024

High School Olympiad Preparation Study Guide

Grade 12

ECONOMICS

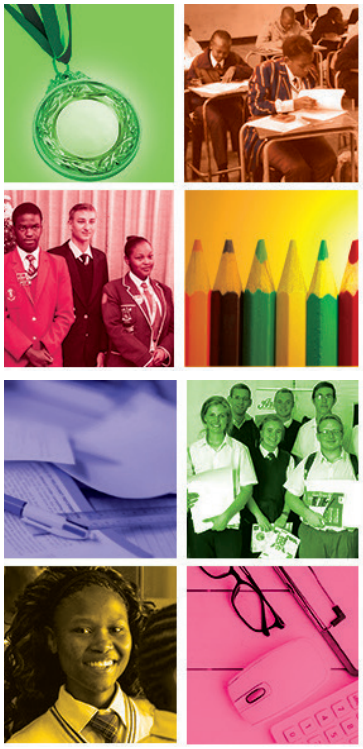

PAST PAPER AND MEMO
ROUND ONE AND TWO
2021 * 2022 * 2023

UNIVERSITEIT VAN PRETORIA
UNIVERSITY OF PRETORIA
YUNIBESITHI YA PRETORIA
Denkleiers • Leading Minds • Dikgopolo tša Dihlalefi

NELSON MANDELA UNIVERSITY

UFS
UNIVERSITY OF THE FREE STATE
UNIVERSITEIT VAN DIE VRYSTAAT
YUNIVESITHI YA FREISTATA

WSU
Walter Sisulu University
In pursuit of excellence

FASSET
Make the future count

DUT
DURBAN UNIVERSITY OF TECHNOLOGY
INYUVESI YASETHEKWINI YEZOBUCHWEPHESHE
Creative. Distinctive. Impactful.

PC Training & BUSINESS COLLEGE EST 1990

NELSON MANDELA UNIVERSITY

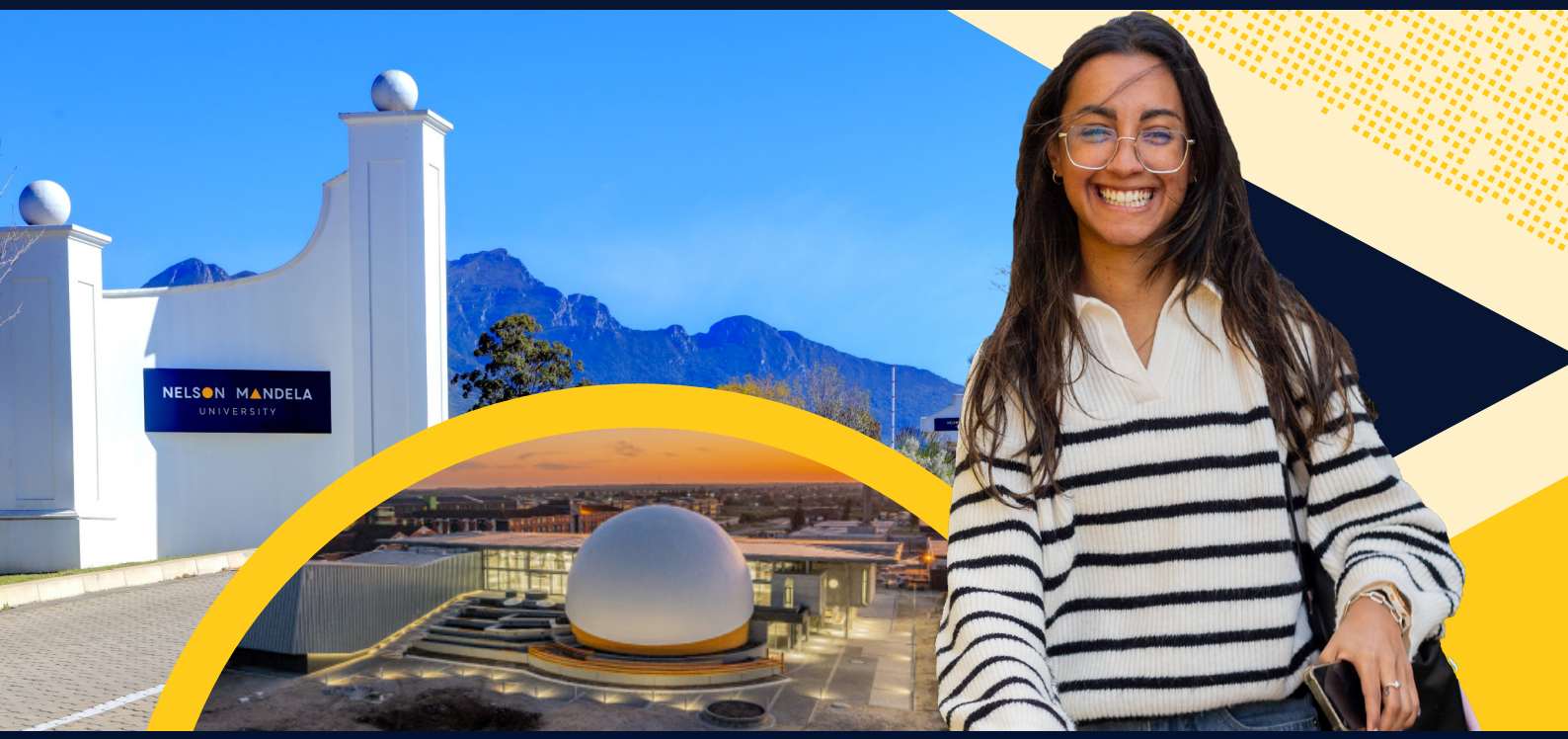

Change the World by applying for a qualification in one of the following study fields:

Accounting • Advertising • Afrikaans • Agricultural Management • Analytical Chemistry • Anthropology • Applied Design • Applied Mathematics • Architectural Technology • Architecture • Art • Auditing • Biochemistry • Biokinetics • Botany• Broadcasting • Building • Business Management • Business Studies • Ceramic Design • Chemistry • Civil Engineering • Clinical Psychology • Computer Science • Communication Networks (IT) • Conservation Biology • Construction Economics • Construction Management • Construction Studies • Counselling Psychology • Chemical Process Technology • Development Studies • Dietetics • Economics • Ecology • Education • Electrical Engineering • English • Environmental Health • Environmental Management • Emergency Medical Care (Paramedic) • Fashion • Financial Accounting • Financial Planning • Fine Art • Foundation Phase Teaching • Forestry • French • FET Teaching • Game Ranch Management • Geography • Geology • Graphic Design • History • Hospitality Management • Human Movement Science • Human Resource Management • Human Settlement Development • Industrial Psychology • Industrial Engineering • Information Systems • Information Technology • Inorganic Chemistry • Interior Design • Internal Auditing • Inventory Management • Intermediate Phase Teaching • isiXhosa • Journalism • Language & Literature • Law • Logistics • Management • Marine Biology • Marine Engineering • Marketing • Mathematics • Mechanical Engineering • Mechatronics • Media, Communication & Culture • Microbiology • Music • Medical Laboratory Science • Medicine & Surgery • Nature Conservation • Nursing • Operations Management • Painting • Pharmacy • Philosophy • Physiology • Photography • Physics • Political Studies • Polymer Technology • Psychology • Public Administration • Public Management • Public Relations Management • Quality Management • Quantity Surveying • Radiography (Diagnostic) • Restoration Ecology • Renewable Energy • Sculpture • Senior Phase Teaching • Social Work • Sociology • Software Development • Sport Management • Sport Science • Statistics • Support Services (IT) • Taxation • Textile Design & Technology • Tourism • Transport Economics • User Support Services (IT) • Visual Arts • Wood Technology • Zoology

Change the World

E info@mandela.ac.za

T 041 504 1111

myfuture.mandela.ac.za

PROVERTO

NATIONAL HIGH SCHOOL OLYMPIAD

ANSWER SHEET ROUND ONE

TODAY'S DATE DAY [ ][ ] MONTH [ ][ ] YEAR 2 0 [ ][ ] GRADE [ ][ ]

SCHOOL NAME [ ]

LEARNER SURNAME [ ]

FIRST NAME INITIALS [ ][ ][ ][ ] DATE OF BIRTH [ ][ ][ ][ ][ ][ ][ ][ ] Female [ ] Male [ ]

LEARNER EMAIL (If available) [ ]

LEARNER Mobile Number 0 [ ][ ][ ][ ][ ][ ][ ][ ][ ]

SELECT THE SUBJECT/SUBJECTS (Mark a block with a X)

ACCOUNTING/REKENINGKUNDE [ ] BUSINESS STUDIES/BESIGHEIDSTUDIES [ ] ECONOMICS/EKONOMIE [ ]

ACCOUNTING / REKENINGKUNDE

1 A B C D	6 A B C D	11 A B C D	16 A B C D	21 A B C D	26 A B C D
2 A B C D	7 A B C D	12 A B C D	17 A B C D	22 A B C D	27 A B C D
3 A B C D	8 A B C D	13 A B C D	18 A B C D	23 A B C D	28 A B C D
4 A B C D	9 A B C D	14 A B C D	19 A B C D	24 A B C D	29 A B C D
5 A B C D	10 A B C D	15 A B C D	20 A B C D	25 A B C D	30 A B C D

TOTAL _____/30

BUSINESS STUDIES / BESIGHEIDSTUDIES

1 A B C D	6 A B C D	11 A B C D	16 A B C D	21 A B C D	26 A B C D
2 A B C D	7 A B C D	12 A B C D	17 A B C D	22 A B C D	27 A B C D
3 A B C D	8 A B C D	13 A B C D	18 A B C D	23 A B C D	28 A B C D
4 A B C D	9 A B C D	14 A B C D	19 A B C D	24 A B C D	29 A B C D
5 A B C D	10 A B C D	15 A B C D	20 A B C D	25 A B C D	30 A B C D

TOTAL _____/30

ECONOMICS / EKONOMIE

1 A B C D	6 A B C D	11 A B C D	16 A B C D	21 A B C D	26 A B C D
2 A B C D	7 A B C D	12 A B C D	17 A B C D	22 A B C D	27 A B C D
3 A B C D	8 A B C D	13 A B C D	18 A B C D	23 A B C D	28 A B C D
4 A B C D	9 A B C D	14 A B C D	19 A B C D	24 A B C D	29 A B C D
5 A B C D	10 A B C D	15 A B C D	20 A B C D	25 A B C D	30 A B C D

TOTAL _____/30

INSTRUCTIONS: Please complete all required information
Colour a circle completely ● CORRECT MARK
Erase any faulty marks completely
Do not fold, tear or damange this form

PROVERTO
Educational Publishers • Opvoedkundige Uitgewers

2021

www.proverto.co.za

High School Olympiad

Guiding the leaders of tomorrow

ECONOMICS

GRADE 12

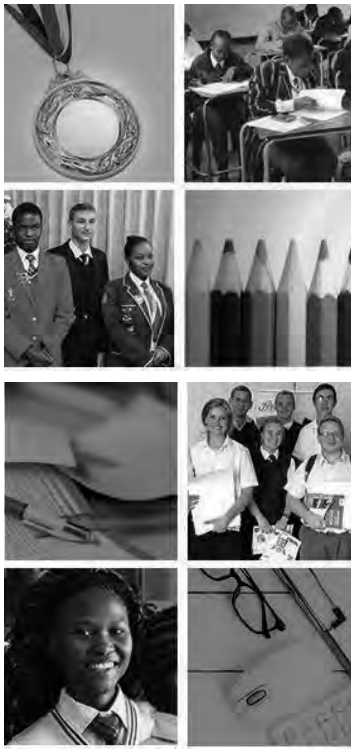

Olympiad Paper

Round One

Marks: 30

Time: 1 hour

Date: 12 May 2021

Instructions

1. Complete questions on the ANSWER SHEET provided.
2. Complete all information on the ANSWER SHEET.
3. The ANSWER SHEET consist of 4 sections. Please select the correct section/subject.
4. There are 4 possible answers per question (A B C D)
   Only one answer is correct.
   Colour a circle completely.
5. Good luck!

PROVERTO EMS OLYMPIAD 2021 – GRADE 12 ECONOMICS

ROUND 1

THE CIRCULAR FLOW

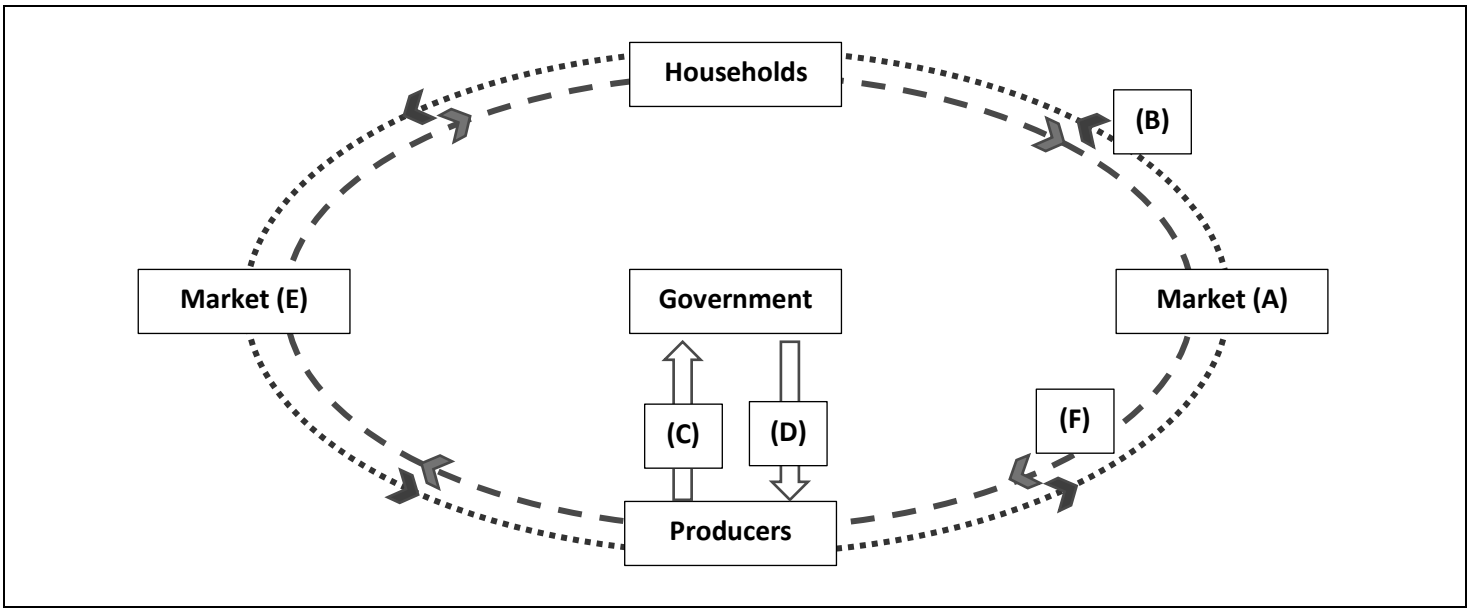

Study the following economic model and answer questions 1 to 5

	Money flow
	Real flow

1. This type of representation in economics is called a _____.

A model
B graph
C law
D relation

2. The market represented by (E) is the market for:

A factors of production.
B goods and services.
C labour and entrepreneurship.
D international trade.

3. The flow indicated as (F) from Market (A) to Producers indicates the flow of:

A factors of production.
B the remuneration of factors of production.
C goods and services.
D the remuneration for goods and services.

DUT

DURBAN UNIVERSITY OF TECHNOLOGY

INYUVESI YASETHEKWINI YEZOBUCHWEPHESHE

2025 Applications to Study @DUT

Open

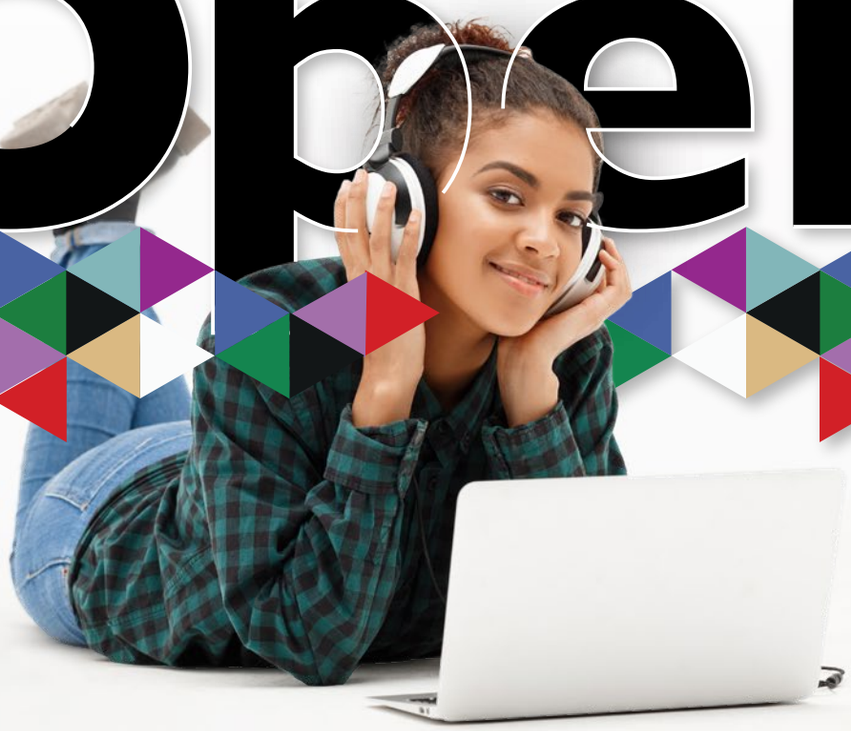

FACULTY OF ACCOUNTING & INFORMATICS

FACULTY OF APPLIED SCIENCES

FACULTY OF ARTS & DESIGN

FACULTY OF ENGINEERING & THE BUILT ENVIRONMENT

FACULTY OF HEALTH SCIENCES

FACULTY OF MANAGEMENT SCIENCES

Apply today via the Central Applications Office (CAO):

WWW.CAO.AC.ZA

For more information on our programmes visit: www.dut.ac.za

DurbanUniversityOfTechnology • @DUT_Tweets • @DUTCampusTV • @DUT_Official1

@DUT_Official • Durban University Of Technology

ENVISION2030

transparency • honesty • integrity • respect • accountability

fairness • professionalism • commitment • compassion • excellence

CREATIVE. DISTINCTIVE. IMPACTFUL.

4. If we assume that this representation is of an economy that is in equilibrium, which one of the following is true?

A NI < NP > NE
B NI = NP = NE
C NI > NP > NE
D NI < NP < NE

5. If Flow (C) represents the flow of goods and services, then Flow (D) most likely represents:

A public goods and subsidies.
B subsidies and taxes.
C public goods and taxes.
D transfer payments and private goods.

6. The following was taken from the SARB Quarterly Bulletin (December 2020).

R million	**2015**	**2016**	**2017**	**2018**	**2019**
Compensation of employees	1 912 083	2 072 859	2 225 800	2 320 179	2 418 544
Net operating surplus	1 079 222	1 123 567	1 226 323	1 249 182	1 296 696
Consumption of fixed capital	560 416	617 969	638 782	1 249 182	713 078
Taxes on production	81 169	85 519	92 072	101 936	105 061
Subsidies on production	7 983	8 356	9 653	6 492	9 796
Taxes on products	440 102	482 772	497 335	545 558	564 866
Subsidies on products	15 126	15 270	17 084	12 951	10 821
Extract from KB601					

The value of the GDP at market prices for 2019 is:

A R 5 451 124 million
B R 3 782 008 million
C R 5 077 628 million
D R 3 651 472 million

7. What will the change in consumption be in a closed economy with no government if there is an increase in investment of R4 000 000, and the marginal propensity to consume (mpc) is 0,75?

A -R16 000 000
B -R1 600 000
C R1 600 000
D R16 000 000

8. What can the government do if the economy starts to show signs of inflation and they want to curb growth in the economy?

A Increase both taxes and imports.
B Decrease government expenditure and increase taxes.
C Increase both imports and the consumption of goods and services.
D Decrease taxes and increase government expenditure.

9. The opposite of a trough is the point on a business cycle where:

A inflation is at its lowest.
B aggregate demand and cost leads to a decrease in investment.
C aggregate economic activity is decreasing.
D the unemployment rate is at its lowest.

10. The phase between a peak and a trough on a business cycle can best be described as:

A a recovery point.
B an expansion phase.
C a contraction phase.
D an optimal output point.

11. During the growth phase, the economic growth rate on a year-to-year basis is:

A negative, at an increasing rate.
B negative, at a decreasing rate.
C positive, at an increasing rate.
D positive, at a decreasing rate.

12. Professor Jan van Heerden writes in the article SA's economic slowdown is structural (https://www.iol.co.za/business-report/opinion/opinion-sas-economic-slowdown-is-structural-29d10f0d-fb37-453d-88a7-a90e503eb6ef) that there are various reasons why South Africa is experiencing a structural slowdown.

Which one of the following will not be regarded as a structural problem?

A The majority of labourers in South Africa have been educated poorly, because the primary and secondary education system is dysfunctional.
B The government system is not functioning optimally, as it suffers from corruption and basic services are not provided adequately.
C Manufacturing plants are not able to employ educated, committed, skilled workers who can perform whatever is required with a high degree of efficiency and reliability, and deliver what foreign firms require.
D An increase in the money supply in order to increase government expenditure and lowering the tax rate on both individuals and businesses.

13. The phase of a business cycle that occurs after a trough and when the growth rate is positive can be described as a _____ phase.

A boom
B contraction
C recession
D depression

14. In an effort to adjust economic growth, the government announces an increase in taxes. This is an example of a/an:

A expansionary fiscal policy.
B contractionary fiscal policy.
C expansionary monetary policy.
D contractionary monetary policy.

15. Which one of the following changes in aggregate demand and aggregate supply will lead to an increase in economic growth?

A An increase in aggregate demand while aggregate supply remains constant.
B An increase in aggregate supply while aggregate demand remains constant.
C A decrease in aggregate demand and a decrease in aggregate supply.
D An increase in aggregate demand and an increase in aggregate supply.

THE PUBLIC SECTOR

16. The GDP of South Africa in current prices from 1985 to 2025 is published on the website https://www.statista.com. The statistics for 2022 – 2025 is calculated using:

A historical models.
B econometric models.
C extrapolation.
D moving averages.

17.

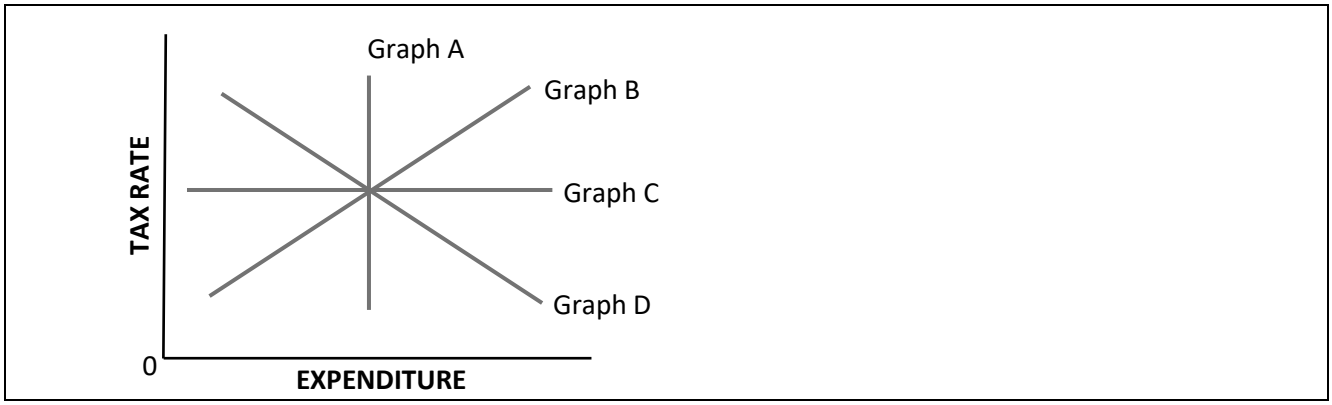

Which graph depicts VAT the best?

A Graph A
B Graph B
C Graph C
D Graph D

18. A large number of fish species have gone extinct due to overfishing. As such, fish in the ocean can best be seen as a:

A common good.
B public good.
C collective good.
D merit good.

19. The government decides to make the Covid-19 vaccine available to all members of the community free of charge. The vaccine can be seen as a:

A common good.
B public good.
C collective good.
D merit good.

20. Which one of the following is not a reason why government will provide merit goods and services?

A To encourage consumption so that positive externalities of merit goods can be achieved.
B To overcome the information failures linked to merit goods.
C Consumption of merit goods is believed often to generate positive externalities – where the private benefit from consumption exceeds the social benefit.
D Because the government believes that consumption should not be based solely on the grounds of ability to pay for a good or service.

21. Government decides to build more wind farms to generate electricity. Which one of the following will be classified as an external cost rather than a private cost?

A The price of the land the farm is built on.
B The expenses incurred in installing the wind turbines.
C Expenses related to the manufacturing of the wind turbines.
D Lower property prices in the area.

22. When the government acquires goods and services for future use, it is classified as:

A government spending.
B government investment.
C monetary policy.
D fiscal policy.

23. Which one of the following is not a reason for government spending?

A To supply goods and services that are not supplied by the private sector.
B To achieve improvements in the demand-side of the macro-economy, such as spending on education and training to improve labour productivity.
C To provide subsidies to industries that may need financial support for either their operation or expansion.
D To help redistribute income and promote social welfare.

FOREIGN EXCHANGE MARKETS

24. Which one of the following best describes an advantage of international trade?

A International trade encourages a country to specialise in producing those goods and services which it can produce at a higher cost, thus increasing the profit opportunity as a result of higher selling prices.
B International trade lowers competition and increases world prices, which provides benefits to consumers by raising the purchasing power of their own income, and leads to a rise in producer surplus.
C The quality of goods and services can increase as competition encourages innovation, design and the application of new technologies.
D Local producers, who may supply a unique product tailored to meet the needs of the domestic market can sell their products at higher prices because consumers will not be interested in cheaper imports.

25. Country X and Country Y both produce two chocolates, FOMOs and YOLOs. Their potential production, using all their resources, is shown in the following table:

	COUNTRY X	**COUNTRY Y**
FOMO	300	350
YOLO	60	210

In this example, Country Y has:

A an absolute advantage in both products and a comparative advantage in YOLOs.
B an absolute disadvantage in both products and a comparative advantage in YOLOs.
C an absolute advantage in both products and a comparative disadvantage in FOMOs.
D an absolute disadvantage in both products and a comparative advantage in FOMOs.

26. Possible reasons for a current account surplus are:

(a) surplus of savings over investments.
(b) significant long-run competitive advantage.
(c) long-run rise in global prices of main exports.
(d) structural increase in net investment income.

Which of the possibilities are TRUE?

A (a), (c) and (d)
B (b) and (d)
C only (c)
D (a), (b), (c) and (d)

Answer questions 27 and 28 based on these figures.

On 8 March 2021, ZAR1.000 = €0,054.
On 11 March 2021, ZAR1.000 = €0,056.

27. The Rand _____ against the Euro.

A devaluated
B revaluated
C depreciated
D appreciated

28. On 11 March 2021, imports of €1 000 will:

A cost R661,38 more.
B cost R661,38 less.
C cost the same.
D Impossible to say.

29. In order to reduce a current account deficit, the government needs to intervene.

(a) Reduce consumer spending.
(b) Increase consumer spending.
(c) Supply side policies to improve competitiveness.
(d) Demand side policies to improve competitiveness.
(e) Devaluation of the exchange rate.
(f) Revaluation of the exchange rate.

The best policies to attain the goal of reducing the current account deficit are:

A (a), (c) and (f)
B (b), (d) and (e)
C (b), (d) and (f)
D (a), (c) and (e)

30. Due to the implementation of new technology, Country H experiences an increase in productivity. This will cause the currency of Country H to _____ because goods are produced at a _____ price.

A appreciate; lower
B depreciate; lower
C appreciate; higher
D depreciate; higher

PROVERTO
Educational Publishers • Opvoedkundige Uitgewers

2022

www.proverto.co.za

High School Olympiad

Guiding the leaders of tomorrow

ECONOMICS

GRADE 12

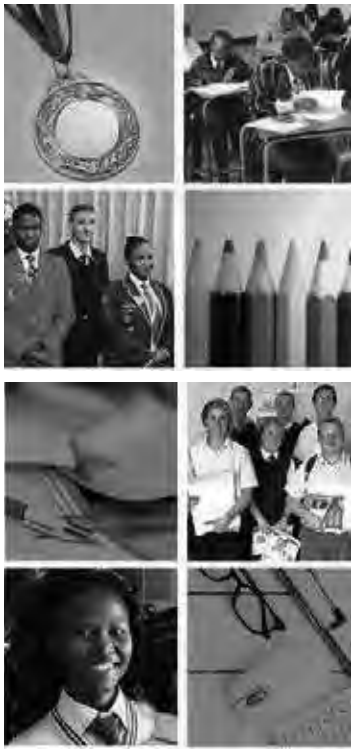

Olympiad Paper

Round One

Marks: 30

Time: 1 hour

Date: 11 May 2022

Instructions

1. Complete questions on the ANSWER SHEET provided.
2. Complete all information on the ANSWER SHEET.
3. The ANSWER SHEET consist of 4 sections. Please select the correct section/subject.
4. There are 4 possible answers per question (A B C D)
   Only one answer is correct.
   Colour a circle completely.
5. Good luck!

THE CIRCULAR FLOW

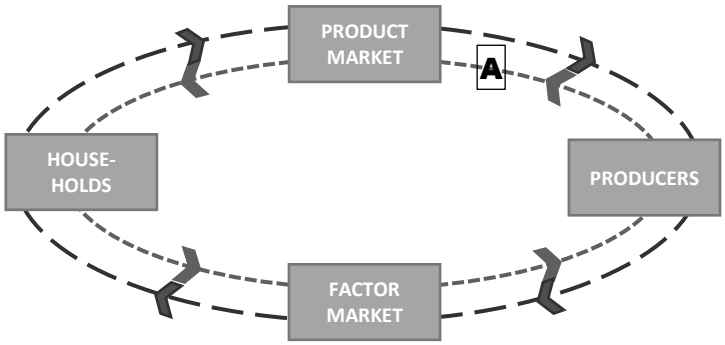

Study the following graphical representation and answer questions 1 to 8.

1. This is an example of an economic:

A schedule.
B module.
C model.
D graph.

2. Which one of the following will be classified as factor income for households?

A SASSA grant.
B Unemployment allowance.
C Pocket money paid to children.
D Interest received on a fixed deposit.

3. The flow identified as A shows the flow of:

A factors of production.
B the remuneration of factors of production.
C goods and services.
D the remuneration for goods and services.

4. Assume the government is added to this representation. This will lead to an increase in the consumption of:

(i) domestic goods and services.
(ii) foreign goods and services.
(iii) domestic factors of production.
(iv) foreign production factors.

A (i) and (ii)
B (ii) and (iii)
C (iii) and (iv)
D (i) and (iv)

5. The factor market is any place where:

A households sell products and businesses buy products.
B households sell resources and businesses buy resources.
C businesses sell resources and households buy resources.
D businesses sell products and households buy products.

6. In this representation of the economy, the flow of goods and services is shown as a:

A counterclockwise real flow.
B counterclockwise money flow.
C clockwise real flow.
D clockwise money flow.

7. Money that flows from the government to companies and to households is respectively known as:

A subsidies and transfer payments.
B transfer payments and subsidies.
C taxes and investments.
D investments and taxes.

8. All of the following, except ONE, is an example of money flows between the government and companies. Which one is the exception?

A Non-interest-bearing loans.
B Loan guarantees.
C Tax concessions.
D Public facilities provided at low profit mark-up.

The following is an extract from the SARB Quarterly Bulletin (December 2020). Answer questions 9 and 10.

R million	2019	2020
Compensation of employees	2 734 173	2 655 034
Net operating surplus	1 473 181	1 481 097
Consumption of fixed capital	725 794	753 852
Taxes on production	117 394	119 138
Subsidies on production	11 256	11 249
Taxes on products	580 753	538 007
Subsidies on products	15 006	14 804

Extract from KB601

9. The difference between the gross value added at factor cost and the gross value added at basic prices for 2020 is:

A 107 889
B 130 387
C 523 203
D 552 811

10. Which of the following is NOT included in the net operating surplus?

A Monthly payments tenants make to landlords.
B Wages and salaries received by households.
C Interest households receive on savings deposits.
D Depreciation of rental properties.

The following is an extract from the SARB Quarterly Bulletin (December 2020). Answer questions 11, 12 and 13.

R million	2013	2015	2018	2020
Gross national income at market prices	3 775 107	4 319 512	5 208 245	5 428 519
Real gross national income	4 201 574	4 319 512	4 484 716	4 377 699

Extract from KB601

11. In order to calculate the GNI per capita, the:

A GDP must be deflated when prices rise and inflated when prices fall.
B GNI must be divided by the number of citizens of a country.
C real GNI must be multiplied with the GDP-deflator.
D GNI must be based on prices that prevailed in a base year.

12. Which year is the base year?

A 2013
B 2015
C 2018
D 2020

13. Calculate the GDP-deflator for 2013.

A -426 467
B +426 467
C +11.3%
D +10.2%

BUSINESS CYCLES

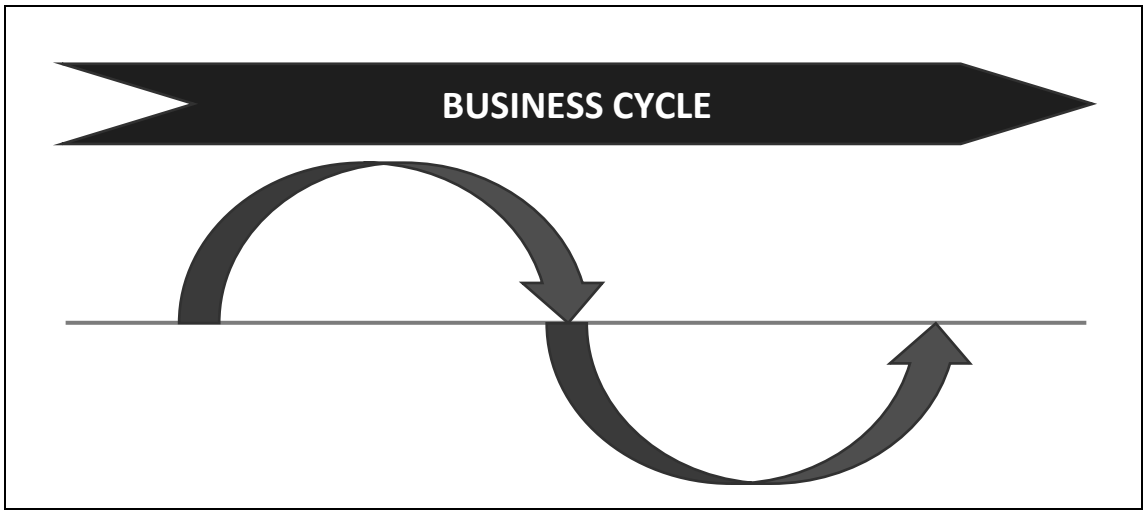

Study the following representation of the business cycle and answer questions 14 to 19.

14. A typical business cycle goes through four phases, namely:

A recovery, optimisation, regression and growth.
B demand, supply, equilibrium and balance.
C summit, depression, decline and incline.
D peak, recession, trough and expansion.

15. The phase between the through and a peak can best be described as:

A a recovery point.
B an expansion phase.
C a contraction phase.
D an optimal output point.

16. During the recession phase, the economic growth rate on a year-to-year basis is:

A negative, at an increasing rate.
B negative, at a decreasing rate.
C positive, at an increasing rate.
D positive, at a decreasing rate.

17. The slow-down in economic activities due to the lockdown periods during COVID-19 can be best described as a result of:

A exogenous reasons.
B endogenous reasons.
C structural reasons.
D monetary reasons.

18. In an effort to stimulate the economy by means of fiscal measures, the government must:

A increase government spending.
B decrease government spending.
C increase the money supply.
D decrease the money supply.

19. Which one of the following changes in aggregate demand and aggregate supply will lead to a decrease in economic growth?

A An increase in aggregate demand while aggregate supply remains constant.
B An increase in aggregate supply while aggregate demand remains constant.
C A decrease in aggregate demand and a decrease in aggregate supply.
D An increase in aggregate demand and an increase in aggregate supply.

THE PUBLIC SECTOR

20. The SARB adapts the national income statistics in each new issue of the SARB Bulletin. The statistics, as adapted for the years prior to 2022, is calculated using:

A historical data.
B econometric models.
C extrapolation.
D moving averages.

21.

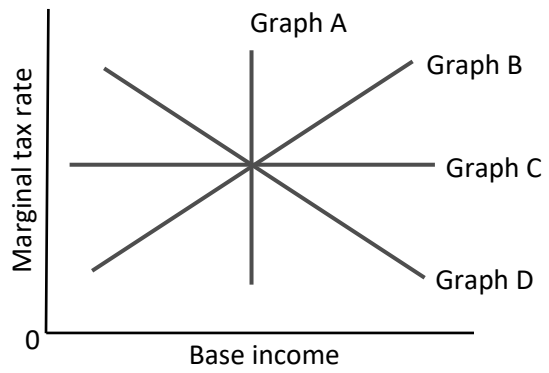

Which graph depicts tax on companies?

A Graph A
B Graph B
C Graph C
D Graph D

22. The government purchases more masks and gives it to citizens for personal protection during the COVID-19 pandemic. This is classified as:

A government spending.
B government investment.
C monetary policy.
D fiscal policy.

23. The government produces public goods. Which of the following characteristics are necessary for a good or service to be classified as public goods?

(i) Rivalry
(ii) Non-rivalry
(iii) Excludability
(iv) Non-excludability

A Only (i)
B (i) and (ii)
C (i) and (iii)
D (ii) and (iv)

24. It is the role of government to reallocate resources from the production of private goods to the production of public goods. How does the government fulfil this role?

A Government will increase private demand for private goods.
B Government will increase taxes on households and private businesses.
C Government will decrease government spending.
D Government will decrease government investment.

25. Which one of the following is true? In a free market, there will be:

A overconsumption of merit goods and underconsumption of demerit goods.
B overconsumption of both merit goods and demerit goods.
C underconsumption of merit goods and overconsumption of demerit goods.
D underconsumption of both merit goods and demerit goods.

26. Which one of the following statements with reference to quasi-public goods are incorrect?

A Quasi-public goods have characteristics of both public and private goods.
B The private sector provides all quasi-public goods as government lacks the initiative to produce them.
C The government will produce quasi-public goods as the private sector under-allocates resources to their production.
D Quasi-public goods include goods and services such as education, roads, police, firefighting, museums, preventative medicines and waste disposal.

FOREIGN EXCHANGE MARKETS

27. Which one of the following best describes an advantage of international trade?

A International trade encourages a country to specialise in producing those goods and services which it can produce at a higher cost, thus increasing the profit opportunity as a result of higher selling prices.
B International trade lowers competition and increases world prices, which provides benefits to consumers by raising the purchasing power of their own income, and leads to a rise in producer surplus.
C The quality of goods and services can increase as competition encourages innovation, design, and the application of new technologies.

D Local producers who can supply a unique product tailored to meet the needs of the domestic market, can sell their products at higher prices because consumers will not be interested in cheaper imports.

28. Jabu and Jessica are working in a small factory where they make dolls for the export market. Jessica can make 22 units of Doll A and 26 units of Doll B in one day. Jabu can make 20 units of Doll A and 12 units of Doll B in one day. According to the information provided:

A Jabu should not produce dolls at all.
B both should continue to produce the number of units they are currently producing.
C Jessica should specialise in Doll A and Jabu should specialise in Doll B.
D Jabu should specialise in Doll A and Jessica should specialise in Doll B.

Study the following information and answer questions 29 and 30.

February 2020	€1.00 : R17.50
February 2021	€1.00 : R18.50

29. From February 2020 to February 2021 the Rand _____ against the Euro.

A appreciated
B depreciated
C devaluated
D revaluated

30. In both years, a South African company imported 100 000 kg of tea from Europe at €10 per kg. Import duties are calculated as 10 cents per kg. What will the difference be between the import duties payable each year?

A R0
B R1.00
C R100 000
D R1 000 000

PROVERTO
Educational Publishers • Opvoedkundige Uitgewers

2023

www.proverto.co.za

High School Olympiad

Guiding the leaders of tomorrow

ECONOMICS

GRADE 12

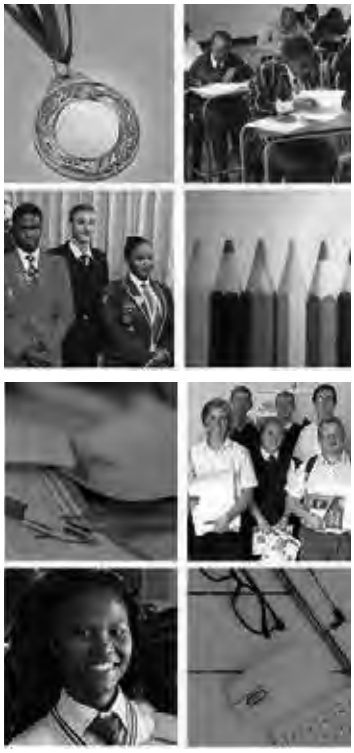

Olympiad Paper

Round One

Marks: 30

Time: 1 hour

Date: 10 May 2023

Instructions

1. Complete questions on the ANSWER SHEET provided.
2. Complete all information on the ANSWER SHEET.
3. The ANSWER SHEET consist of 4 sections. Please select the correct section/subject.
4. There are 4 possible answers per question (A B C D)
   Only one answer is correct.
   Colour a circle completely.
5. Good luck!

THE CIRCULAR FLOW

1. The schematic representation of the circular flow is known as an economic _____.

A schedule.
B model.
C module.
D graph.

2. Which of the following best defines factor of production remuneration?

A The amount of profit a firm earns.
B The amount paid to workers for their labor.
C The cost of raw materials used in production.
D The amount paid to banks for money borrowed.

3. Which sector of the circular flow of income and expenditure is responsible for producing goods and services?

A Government sector.
B Financial sector.
C Household sector.
D Business sector.

4. What will be the impact of an increase in government spending on the circular flow of income and expenditure?

A It will decrease the overall level of economic activity.
B It will increase the level of imports.
C It will increase the level of exports.
D It will increase the level of national income.

5. What are the potential effects of a decrease in interest rates on the circular flow of income and expenditure?

A Increased consumer spending, increased investment, increased economic growth.
B Decreased consumer spending, decreased investment, decreased economic growth.
C Increased consumer spending, decreased investment, increased economic growth.
D Decreased consumer spending, increased investment, increased economic growth.

6. Country Z has a GDP of R12 000 000 000 and a population of 10 000 000. The GDP per capita is __.

A R12 000
B R1 200
C R120
D R12

7. Country Q's GDP increases by 5% on a year-to-year basis. During the same time, the population also increases by 5%. What happens to the GDP per capita?

A It increases by 10%.
B It increases by 5%.
C There is no effect on the GDP.
D The GDP decreases by 10%.

8. Which of the following is an example of government spending in the C+I+G+X-M formula?

A A family buying a new car.
B A company building a new factory.
C A government constructing a new highway.
D An individual investing in the stock market.

9. Which of the following best describes the circular flow of income and expenditure?

A The flow of goods and services from households to firms, and the flow of money from firms to households.
B The flow of money from households to firms, and the flow of goods and services from firms to households.
C The flow of money from firms to households, and the flow of goods and services from households to firms.
D The flow of goods and services from firms to households, and the flow of money from households to firms.

10. Which of the following is an example of leakages in the circular flow of income and expenditure?

A Government spending on infrastructure.
B Investment in new machinery by a firm.
C Household savings in a bank account.
D Business profits invested in the stock market.

11. Which of the following is an example of injections in the circular flow of income and expenditure?

A Household expenditure on consumer goods.
B A producer expanding his local production plant.
C Government taxation on income.
D Payments of wages and salaries to workers.

12. What is the significance of the circular flow of income and expenditure for the economy?

A It ensures that there is a constant flow of money and goods between households and firms.
B It allows households to consume goods and services, and firms to earn income.
C It shows how money circulates through the economy, creating economic growth and development.
D It highlights the interdependence of households, firms, and government in the economy.

13. Which of the following best describes the multiplier effect in the circular flow of income and expenditure?

A The process by which an increase in investment leads to a larger increase in national income.
B The process by which a decrease in consumption leads to a decrease in national income.
C The process by which government spending leads to inflation and a decrease in real output.
D The process by which households and firms respond to changes in the price level by adjusting their spending

BUSINESS CYCLES

14. Which of the following best describes a business cycle?

A The regular ups and downs of economic growth over time.
B The process of starting and running a new business.
C The relationship between supply and demand in a market.
D The cycles of profits and losses in consecutive financial years.

15. During which phase of the business cycle is the economy at its peak?

A Expansion
B Contraction
C Trough
D Recovery

16. Which of the following is NOT a characteristic of the expansion phase of the business cycle?

A Rising employment rates.
B Increasing business disinvestment.
C Rising consumer spending.
D Increasing gross domestic product.

17. Which of the following best describes the relationship between the unemployment rate and the business cycle?

A Unemployment rates are highest during the expansion phase of the business cycle.
B Unemployment rates are lowest during the expansion phase of the business cycle.
C Unemployment rates are highest during the contraction phase of the business cycle.
D Unemployment rates are lowest during the trough phase of the business cycle.

18. Which of the following is an example of a leading economic indicator?

A Unemployment rate.
B Gross domestic product.
C Consumer price index.
D Building permits.

19. Which of the following is a potential negative consequence of government intervention during a recession?

A Increased economic growth.
B Increased government debt.
C Increased consumer spending.
D Increased business investment.

20. Which of the following is an example of a macroeconomic variable that can be used for economic forecasting?

A Inflation rate.
B Price of a specific stock.
C Number of employees at a particular company.
D Demand for a particular product.

THE PUBLIC SECTOR

21. Which of the following is a characteristic of the public sector?

A Profit maximisation.
B Private ownership.
C Competition.
D Government ownership.

22. Which of the following is an example of a government transfer payment?

A A company paying wages to its employees.
B An individual receiving an old age grant.
C A household paying property taxes.
D A business paying rent for its office space.

23. Which of the following statements is true regarding the public sector?

A It is entirely funded by private individuals and businesses.
B Its primary objective is to maximise profits.
C It provides goods and services to the general public.
D Its activities are always less efficient than those of the private sector.

24. Which of the following is a disadvantage of government intervention in the economy?

A It can lead to the provision of public goods that would otherwise be under-provided.
B It can lead to a misallocation of resources.
C It can result in excessive competition.
D It can cause firms to maximise profits at the expense of consumer welfare.

25. What is the main difference between a public good and a private good?

A Public goods are excludable, while private goods are non-excludable.
B Public goods are rivalrous, while private goods are non-rivalrous.
C Public goods are provided by the government, while private goods are provided by the market.
D Public goods are scarce, while private goods are abundant.

THE FOREIGN EXCHANGE MARKET

26. Which of the following is NOT a reason for international trade?

A To obtain goods and services that a country cannot produce itself.
B To increase employment opportunities in a country.
C To benefit from economies of scale.
D To increase the variety of goods and services available to consumers.

27. Which of the following is an example of an absolute advantage?

A A country that produces both wheat and cloth but can only produce wheat more efficiently than another country.
B A country that produces both wheat and cloth but produces both wheat and cloth with the same efficiency than the other country.
C A country that can produce both wheat and cloth more efficiently than another country.
D A country that can produce neither wheat nor cloth efficiently compared to another country.

28. Which of the following is an example of a tariff?

A A limit on the number of cars that can be imported from another country.
B A tax on imported steel.
C A limit on the value of cars that can be imported from another country.
D A ban on imported goods.

29. Due to the depreciation of the domestic currency, it is expected that ____.

A the domestic currency will be devaluated.
B the domestic currency will be revaluated.
C exports will decrease.
D exports will increase.

30. Which of the following makes up the balance of payment?

i. Current account.
ii. Capital transfer account.
iii. Financial account.
iv. Real account.
v. Reserve account.
vi. Trade account

A ii, iii, iv, vi
B i, ii, iii, v
C iii, iv, v, vi
D i, iv, v

#ChooseUP

Imagine your future
#ChooseUP

Our degrees are **internationally recognised**.

Our alumni are **highly sought after**.

We have **support programmes** to assist our students to succeed.

We help to **prepare you** for the **world of work**.

Your future matters.

www.up.ac.za/programmes

UNIVERSITEIT VAN PRETORIA
UNIVERSITY OF PRETORIA
YUNIBESITHI YA PRETORIA

Make today matter

www.up.ac.za

PROVERTO
Educational Publishers • Opvoedkundige Uitgewers

2021

www.proverto.co.za

High School Olympiad

Guiding the leaders of tomorrow

ECONOMICS

GRADE 12

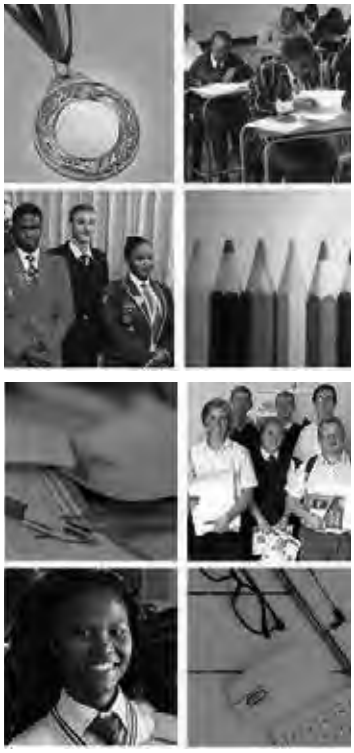

Olympiad Paper

Round Two

Marks: 30

Time: 1 hour

Date: 04 Aug 2021

Instructions

1. Complete questions on the ANSWER SHEET provided.
2. Complete all information on the ANSWER SHEET.
3. The ANSWER SHEET consist of 4 sections. Please select the correct section/subject.
4. There are 4 possible answers per question (A B C D)
   Only one answer is correct.
   Colour a circle completely.
5. Good luck!

PROVERTO EMS OLYMPIAD 2021 – GRADE 12 ECONOMICS

ROUND 2

PROTECTIONISM AND FREE TRADE

1. On 30 April 2021, Halima Gikandi, wrote in an article on www.Pri.org that South Africa's resumption of COVID-19 vaccinations has coincided with an extra 1.1 million vaccine doses that were produced locally by South African company Aspen Pharmacare.

This is an example of:

A regulating national trade.
B import substitution.
C protection.
D export promotion.

2. Which one of the following descriptions regarding trade agreements is correct?

A A unilateral trade agreement occurs when two or more countries impose trade restrictions on a specific country and no other country reciprocates.
B Bilateral trade agreements occur where two countries agree to loosen trade restrictions to expand business opportunities between them by lowering tariffs and confer preferred trade status on each other.
C Multilateral trade agreements refer to agreements by more than one country and cover a larger geographic area, which confers a greater competitive advantage on the signatories.
D A non-lateral trade agreement standardises regulations, labour standards and environmental protections, thus reducing the regulations and giving the country's exporters a competitive advantage over its foreign competitors.

3. Quotas and tariffs are tools that can be used to protect domestic markets.

A tariff differs from a quota in the sense that a tariff refers to:

A imports and quotas to exports.
B exports and quotas to imports.
C a surcharge levied on exports, where quotas limit the number of goods that can be exported.
D a surcharge levied on imports, where quotas limit the number of goods that can be imported.

4. South Africa imposes an import quota or tariff on French wine. This leads to an increase in the price of wine overall.

What will most probably be the effect on both domestic wine consumers and domestic wineries?

A Domestic wine consumers will be hurt by the increase in prices, and domestic wineries will benefit from the higher prices.
B Both domestic wine consumers and domestic wineries will be negatively impacted, but this will be compensated for by a decline in deaths caused by motor vehicle accidents.
C Both domestic wine consumers and domestic wine producers will be negatively impacted because of a reduction in competition from overseas.
D Domestic wine consumers will be affected, but the domestic wine producers will lose business as a result of the higher prices.

THE DYNAMICS OF IMPERFECT MARKETS

5. Which ONE of the following is the best example of firms in a perfectly competitive market?

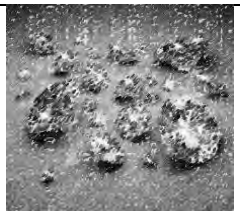	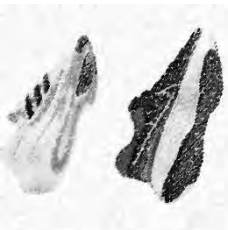	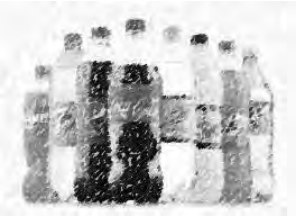	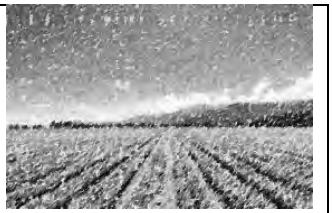
Diamonds	***Sneakers***	***Cool drinks***	***Farming***
A	**B**	**C**	**D**

6. What is the maximum profit that the factory can make from production?

Quantity (Q)	Marginal Revenue (MR)	Marginal Cost (MC)	Marginal Profit (MP)	Total Profit (TP)
1	1200	500		
2	1000	275		
3	800	225		
4	600	250		
5	400	400		
6	200	850		
7	0	1500		
8	-200	2400		

A R2 000 when he produces 4 units, as MR > MC.
B R2 350 when he produces 5 units, as MR > MC.
C R2 350 when he produces 5 units, as MR = MC.
D R1 700 when he produces 6 units, as MR < MC.

7. Calculate the marginal cost (MC) and marginal revenue (MR) when the output increases from 3 to 4 units.

Quantity (Q)	Price (P)	Total Revenue (TR)	Total Cost (TC)
1	1 200	1 200	500
2	1 100	2 200	750
3	1 000	3 000	1 000
4	900	3 600	1 250
5	800	4 000	1 650
6	700	4 200	2 500
7	600	4 200	4 000
8	500	4 000	6 400

	MC	MR
A	400	400
B	250	600
C	200	850
D	350	900

8. If an input is owned and used by a firm, then its:

A explicit cost is zero.
B implicit cost is zero.
C opportunity cost is zero.
D economic cost is zero.

9. Which of the following short-run cost curves declines continuously as production increases?

A Average total cost
B Marginal cost
C Average fixed cost
D Average variable cost

10. Which of the following is correct?

A Perfect competition is when a few firms produce homogeneous goods.
B Monopolistic competition is when many firms produce differentiated goods.
C Oligopoly is when many firms produce differentiated goods.
D Monopoly is when one firm produces homogenous goods.

MARKET FAILURES

11. Which one of the following circumstances does NOT depict market failure?

A Sellers and buyers in the market have access to important information that would affect a buyer's decision-making.
B The market lacks competition because one or a few providers have a disproportionate amount of power within that market.
C An individual's consumption doesn't affect another's ability to access that good or service, and some individuals benefit from the good being provided.
D Costs and benefits are unbalanced for providers in the market.

12. Which of the following will be regarded as market failures?

(i) Air and noise pollution, as it imposes costs on third parties.
(ii) Public education, due to costs on tax payers.
(iii) Online shopping, due to limited internet access and information.
(iv) Public library where books can be borrowed at no cost.

A (i), (iii) and (iv)
B (i), (ii) and (iv)
C (ii) and (iii)
D (i), (ii), (iii) and (iv)

13. Which of the following can be seen as ways that businesses and government respond to market failures?

(i) Designated smoking areas in restaurants.
(ii) Nutritional information is indicated on food labels.
(iii) Advertising time is sold on radio.
(iv) Paid parking at the airport.

A (i), (ii) and (iii)
B (ii) and (iv)
C (ii), (iii) and (iv)
D (iii) and (iv)

14. Which of the following can be seen as the effects/results of market failures?

(i) No business is willing to supply a good or service, despite there being a demand.
(ii) The business may be a monopoly and can restrict supply in order to keep prices high.
(iii) As a result of taxes, farmers significantly overproduce goods and as a result much of it must be thrown away.
(iv) Society gains a benefit that is not paid for directly by the consumer of the good.

A (i), (iii) and (iv)
B (i), (ii) and (iv)
C (ii) and (iii)
D (i), (ii), (iii) and (iv)

THE DYNAMICS OF PERFECT MARKETS

15. Perfect competition is an industry with:

A many buyers and many sellers.
B only one or two buyers, but many sellers.
C many buyers, but only one or two sellers.
D only one or two buyers and one or two sellers.

16. Clear Water Ltd. is a perfectly competitive firm.

The demand for water from Clear Water Ltd. has:

A elasticity equal to the price of water.
B unitary elasticity.
C infinite elasticity.
D zero elasticity.

17. Flipper Good sells fried fish and operates in a perfectly competitive environment. In order to maximise their economic profit, they will sell their fried fish:

A at market price.
B above market price.
C below market price.
D at total market price.

18.

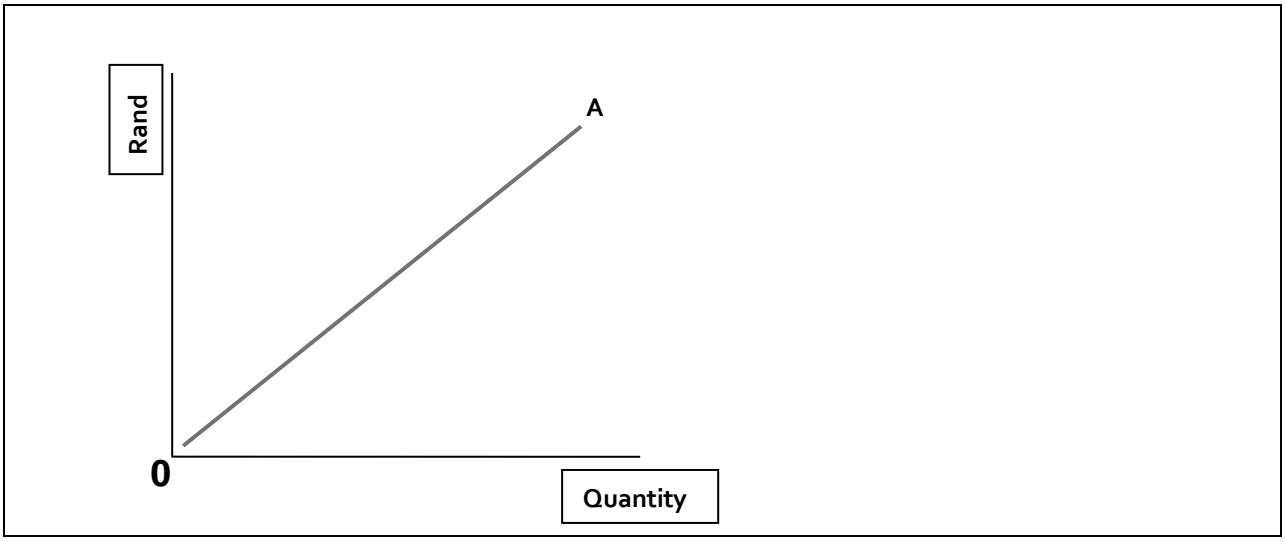

The following graph shows the total revenue line of Charlie's Chocolates. Charlie's Chocolates operates in a _____ market.

A monopolistic competition
B monopoly
C oligopoly
D perfect competition

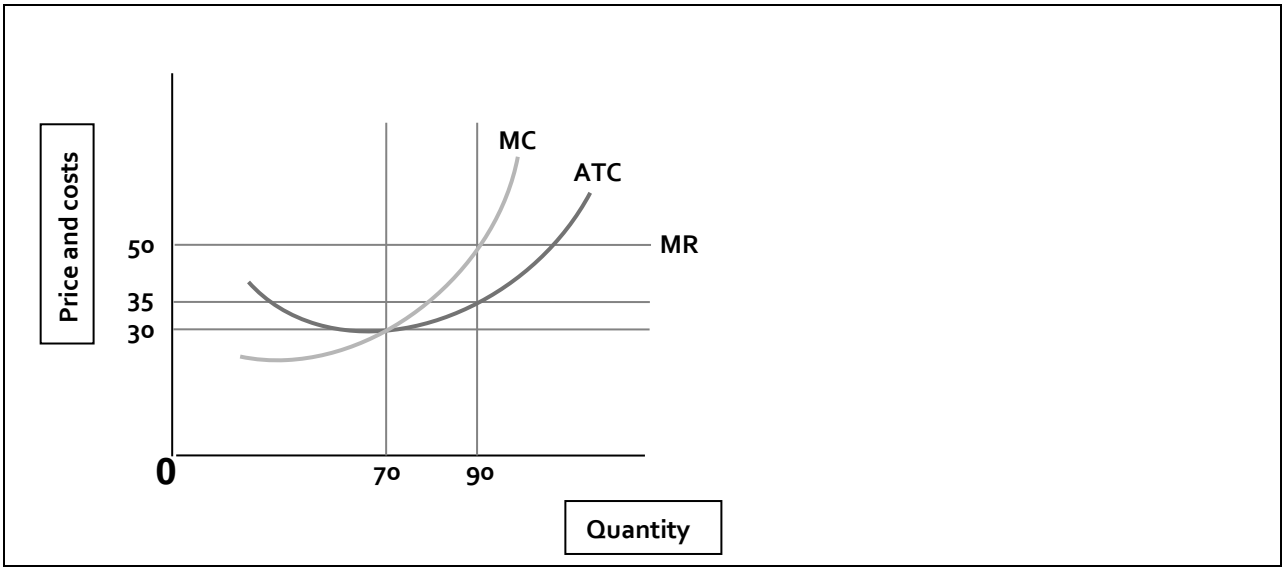

The following graph shows the marginal cost and the average total cost curves of Firm T.

19. In this graph, the firm is making a:

A profit of (90 x 50) – (90 x 35).
B loss of (90 x 35) – (90 x 50).
C profit of (90 x 35) – (70 x 35).
D loss of (70 x 35) – (90 x 35).

THE CIRCULAR FLOW, NATIONAL AGGREGATES AND BUSINESS CYCLES

20. During the _____ phase of the business cycle, both the velocity of money supply and investment is high.

A expansion
B recovery
C recession
D depression

21. Which one of the following best describes a complete business cycle?

A Expansion, Peak, Recession, Depression, Trough, Recovery.
B Expansion, Recession, Depression, Recovery.
C Depression, Recession, Expansion, Recovery.
D Depression, Trough, Recession, Expansion, Peak, Recovery.

22. Where can injections be found in the standard circular flow model of the macro economy of a country?

A Households
B Producers
C Product market
D Factors of production market

23. The level of economic activity in a country will:

A change irrespective of changes in either injections or withdrawals.
B grow if the value of injections is greater that the value of withdrawals.
C increase if S + T – M = I + G – X.
D grow if there is no influence from the financial, foreign and government sectors.

24. South Africa sent doctors to Botswana to help with curbing the spread of COVID-19.

The remuneration paid to them will:

A have no influence on the national figures of South Africa.
B have no influence on the national figures of Botswana.
C be added to the GNP of South Africa.
D be added to the GNP of Botswana.

THE PUBLIC SECTOR, FOREIGN EXCHANGE MARKET, EXCHANGE RATES AND THE BALANCE OF PAYMENTS

25. Which of the following is not a typical macro economic issue?

A A situation of constantly rising prices of commodities and factors of production.
B Periodic fluctuations in the levels of economic or business activities.
C The trend in the nation's total output over the short run.
D The rate at which a country's economy is exchanged for another currency.

26. Which one of the following can be seen as a way government can influence economic growth by means of supply-side policies?

A Cutting taxes to increase disposable income and encourage spending.
B Lowering the repo-rate.
C Influencing the willingness to work.
D Privatisation and deregulation.

27. The Balance of Payments of Country C shows a trade surplus.

This means that there is a:

A net inflow of domestic currency from foreign markets.
B net inflow of foreign currency from foreign markets.
C a real outflow of domestic currency from foreign markets.
D a real outflow of foreign currency from foreign markets.

28. On 30 March 2021 Reuters wrote in an article that South Africa recorded foreign direct investment (FDI) inflows of 16.0 billion rand (www.reuters.com).

Which one of the following is not seen as FDI?

A A foreign investor purchases shares in a company in South Africa.
B A foreign investor sets up a new company in South Africa.
C A foreign investor expands the operation of an existing company in South Africa.
D A foreign investor borrows funds from a company in South Africa.

29. An appreciation of the South African Rand against the Yen will lead to a/an:

A decrease in South Africa's exports to Japan, and worsen the South African current account balance.
B decrease in South Africa's imports from Japan, and improve the South African current account balance.
C increase in South Africa's exports to Japan, and improve the South African current account balance.
D increase in Japan's imports from South Africa, and worsen the South African financial account.

30. What would the effect of an appreciation of the Rand on the SA economy be?

A The foreign price of SA exports will increase.
B Imported goods will be more expensive.
C Lower economic growth as domestic aggregate demand will decrease.
D Lower aggregate demand will lead to lower demand-pull inflation.

PROVERTO
Educational Publishers • Opvoedkundige Uitgewers

2022

www.proverto.co.za

High School Olympiad

Guiding the leaders of tomorrow

ECONOMICS

GRADE 12

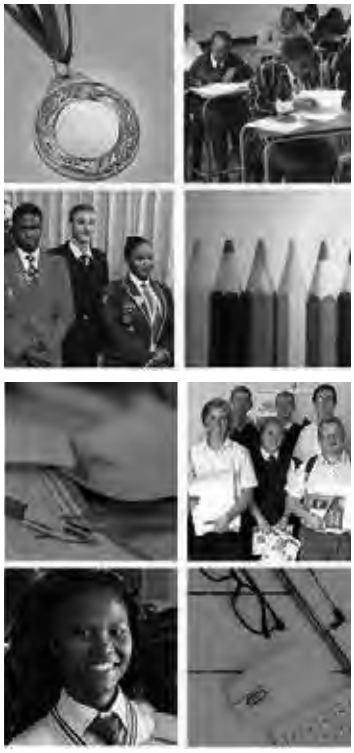

Olympiad Paper

Round Two

Marks: 30

Time: 1 hour

Date: 3 August 2022

Instructions

1. Complete questions on the ANSWER SHEET provided.
2. Complete all information on the ANSWER SHEET.
3. The ANSWER SHEET consist of 4 sections. Please select the correct section/subject.
4. There are 4 possible answers per question (A B C D)
   Only one answer is correct.
   Colour a circle completely.
5. Good luck!

CIRCULAR FLOW

1. The circular flow model shows the relationship between:

A the primary, secondary and tertiary sectors in the economy.
B needs and wants in the economy.
C what to produce, how to produce, and for whom to produce.
D the various role players and their interdependence in the economy.

2. Which one of the following is true with regards to factor markets?

A Households employ resources from producers in exchange for factor remuneration.
B Households purchase final goods and services from producers as part of final consumption expenditure.
C Households sell their factors of production to firms in exchange for wages, interest, profits and rent.
D Firms and the government purchase goods for final and intermediate consumption.

NATIONAL AGGREGATES & MULTIPLIER

3. Which one of the following examples is NOT considered to be investment as seen in Economics?

A Agnes opens a fixed deposit for a 24-month term to get higher interest on her savings.
B Ben, a farmer, rebuilds a storage facility on his farm after it has burned down.
C Caroline updates her laptop with the latest version of the computer program she uses to do her job.
D Derick builds a new factory to produce personal protective wear.

4. An economist wants to compare the production output of various countries. Which one of the following must she study?

A Consumer price index.
B Gross domestic product.
C Unemployment rate.
D Index of leading indicators.

5. Which one of the following would you include when calculating the GDP of a country?

A A hairdresser cuts the hair of her children.
B A family contributes to the SPCA.
C A house is bought by a second owner.
D The army buys a new fighter jet.

6. Ethel has started her own business baking birthday cakes. Which of the following would be considered an intermediate good or service for her business?

A The baking tins and utensils she bought.
B The stove and other small appliances she bought.
C The ingredients she bought.
D The rent she pays for her workspace.

7. The following reflects the hypothetical economy of Country Z:

Year	Nominal GDP	Index (1990 = 100)	Index (2000 = 100)
1990	R500 000 000	100	(I)
2000	R1 200 000 000	200	100

If 2000 was the base year, the value of the index number indicated as (I) and rounded to the nearest whole number would be _____.

A 0
B 42
C 100
D 200

BUSINESS CYCLES

8. The South African government announced a decrease of R1.50 per litre in the fuel price as part of their two-month tax holiday initiative. This forms part of a/an _____ policy.

A restrictive fiscal
B expansionary fiscal
C restrictive monetary
D expansionary monetary

9. The turning points of a business cycle is known as:

A expansion and peak.
B peak and contraction.
C contraction and trough.
D peak and trough.

10. Which one of the following does not describe a typical characteristic of business cycles?

A Business cycles vary in duration.
B Business cycles vary in intensity.
C Business cycles have a set pattern.
D Business cycles follow a perfectly timed sequence.

PUBLIC SECTOR

11. South Africa is deemed to have a mixed economy. This means that:

A both the production sector and the service sector are important components of the economy as a whole.
B both labour and capital are major role players in the production of goods and services in the economy.
C goods and services are produced by either private or public firms, depending on the profitability of the products produced or services delivered.
D the labour force consists of both highly skilled workers and less skilled workers.

12. The transfer of ownership of assets from the public sector to the private sector is known as:

WALTER SISULU UNIVERSITY

Study with us.

CHOOSE FROM OVER

170 PROGRAMMES

IN OUR **7 FACULTIES** SITUATED IN THE EASTERN CAPE

Applications open from 1 April 2024

Kindly note that applications close on 31 October 2024 for SA applicants, and closes on 30 September 2024 for international applicants.

visit **www.wsu.ac.za** to

Apply >>>

You may also scan QR Code

@WalterSisuluUni

www.wsu.ac.za

WSU Walter Sisulu University

In pursuit of excellence

A parastatal transfers.
B subsidies.
C nationalisation.
D privatisation.

13. The personal income tax system in South Africa is:

A direct and progressive.
B direct and regressive.
C indirect and progressive.
D indirect and regressive.

INTERNATIONAL TRADE

14. The most compelling reason for trade is that:

A some countries prefer to focus on the production of one product.
B resources are not equally distributed among countries.
C the opportunity to make profit is enhanced.
D interest rates are not the same in all countries.

15. International trade will most likely result in short-term unemployment in industries that:

A focus only on national trade.
B focus only on international trade.
C are competing for imports.
D focus on both national and international trade.

16. Which one of the following is NOT a reason for international trade?

A Production costs in one country is higher than in another country.
B Prices in one country are higher than in another country.
C The productivity of labour in one country is lower than in another country.
D One country gains political advantage over another if they import more and export less.

17. The government implements legislation that would limit the practice of foreign sourcing of motor vehicle parts. This legislation can be best described as:

A tariff quotas.
B export subsidies.
C voluntary export quotas.
D local content requirement.

18.

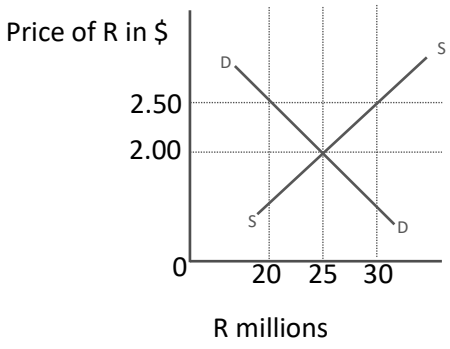

The following hypothetical graph shows the ZAR which is in equilibrium. What does the South African Reserve Bank have to do to achieve an exchange rate of ZAR1:USD2.50?

A Buy R5 million.
B Buy R10 million.
C Sell R5 million.
D Sell R10 million.

DYNAMICS OF PERFECT MARKETS

19. Products in this market type are so similar that buyers do not care from which business they buy the product. This scenario best describes:

A perfect competition.
B monopolistic competition.
C monopoly.
D oligopoly.

20. Marginal profit is calculated as:

Key: MR – Marginal revenue
MC – Marginal cost
TR – Total revenue
TC – Total cost
Q – Quantity

A MR + MC
B MR – MC
C TR + MC/Q
D (TR + TC)/Q

21. The market demand curve for a perfectly competitive industry is QD = 24 - 2P. The market supply curve is QS = 6 + P. The market will be in equilibrium if:

Key: P – Price
Q – Quantity
D – Demand
S – Supply

	P	Q
A	6	12
B	12	6
C	30	36
D	36	30

22. Which one of the following scenarios best describes the invisible hand principle?

A Peter works at a bakery where he will promote a new line of cookies so that the business can break even on the new line.
B Odette works in a clothing store and she will try to find a selling price that is in her best interest.
C Norman makes home-cooked meals and delivers them to his customers. He will make as many meals as he knows he has customers to buy them.
D Michelle is a substitute teacher and she will work the same number of hours as she gets paid for.

DYNAMICS OF IMPERFECT MARKETS

23. A large number of manufacturers are all selling an identical product. This implies that:

A the market supply curve is horizontal.
B all the manufacturers (sellers) are incurring a loss.
C a single manufacturer cannot change the price.
D market chaos exists as demand and supply can never be in equilibrium.

24. Which one of the following would result in a natural monopoly?

A A firm needs a government-issued licence before it can start to operate.
B A single firm is able to produce at a lower average cost than two or more competitors.
C A firm has an exclusive right to deliver a specific service.
D A firm owns all the patented inputs needed for the production of a specific product.

25. Firm G receives a patent on a product H. Which one of the following statements is not correct?

A Patents stimulate innovation, research and development.
B A patent can be seen as a barrier to entry into a market.
C A patent results in a permanent monopoly for a firm or industry.
D Patents encourage improvement in the quality of goods.

26. Firm F is part of an industry with a large number of firms, differentiated products and free entry and exit to the industry. Firm F operates in a/an:

A perfect competitive industry.
B oligopoly.
C monopolistic industry.
D monopolistic competitive industry.

27. A differentiated product has:

A many perfect substitute products.
B a small number of perfect substitute products.
C similar, but not perfect, substitutes.
D absolutely no substitutes.

28. A trader, functioning in a monopolistic competitive market, undertakes a huge advertising campaign to convince buyers that its product has two advantages on its rivals' products, namely better quality and better value. Which one of the following best describes the possible effects of the campaign?

	Demand	**Price-elasticity**	**Control over price**
A	Decrease	More demand elastic	Less control over price
B	Decrease	Less demand elastic	Greater control over price
C	Increase	Less demand inelastic	Less control over price
D	Increase	More demand inelastic	Greater control over price

CAUSES AND EFFECTS OF MARKET FAILURES

29. Which one of the following statements about market failure is correct?

A The existence of free riders will result in the over-production of public goods.
B Markets fail to supply merit goods.
C Small firms are usually less efficient than large firms due to diseconomies of scale.
D The social benefits of some private goods exceed the private benefits.

30. Which one of the following would an economist suggest that the government must implement to cope with a negative externality?

A Sin tax
B Vouchers
C Patents
D Subsidies

PROVERTO
Educational Publishers • Opvoedkundige Uitgewers

2023

www.proverto.co.za

High School Olympiad

Guiding the leaders of tomorrow

ECONOMICS

GRADE 12

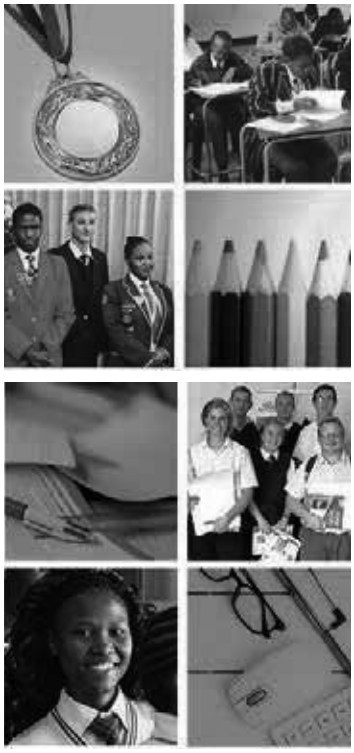

Olympiad Paper

Round Two

Marks: 30

Time: 1 hour

Date: 2 August 2023

Instructions

1. Complete questions on the ANSWER SHEET provided.
2. Complete all information on the ANSWER SHEET.
3. The ANSWER SHEET consist of 3 sections. Please select the correct section/subject.
4. There are 3 possible answers per question (A B C D)
   Only one answer is correct.
   Colour a circle completely.
5. Good luck!

CIRCULAR FLOW, NATIONAL AGGREGATES, AND MULTIPLIER

1. What is the relationship between the product market and the factor market in the circular flow model?

A The product market is where goods and services are produced and the factor market is where households buy these goods and services.
B The product market is where households buy goods and services and the factor market is where firms buy resources.
C The product market is where households sell their labour and the factor market is where firms buy these resources.
D The product market and the factor market are the same in the circular flow model.

2. What happens in the factor market in the circular flow model when firms need more labour?

A The price of goods and services increases.
B The price of goods and services decreases.
C The wage rate increases.
D The wage rate decreases.

3. The role of households in the economy can best be described as _____

A producing goods and services for sale in the market.
B providing labour to companies in exchange for wages.
C regulating the economy through monetary and fiscal policy.
D consuming goods and services produced by companies.

4. How can a government create policies that promote both economic growth and environmental sustainability?

A Encourage companies to increase their use of fossil fuels to stimulate economic growth.
B Provide tax breaks for companies that invest in green technologies and practices.
C Limit regulations on industries to allow for greater flexibility in the marketplace.
D Reduce funding for environmental protection programs to free up resources for economic growth.

5. If the government increases spending by R10 million and the multiplier is 2, what is the expected increase in GDP?

A R40 million
B R30 million
C R20 million
D R10 million

6. If the marginal propensity to consume (MPC) is 0.8, what is the value of the multiplier?

A 0.2
B 1.2
C 4
D 5

BUSINESS CYCLES

7. Which of the following phases of the business cycle is characterised by an increase in economic activity?

A Expansion
B Recession
C Trough
D Peak

8. The primary cause of a revival phase in the business cycle is a/an _____

A increase in consumer demand.
B decrease in government spending.
C decrease in the money supply.
D increase in taxes.

9. Which of the following is not an endogenous factor that can contribute to the business cycle?

A Fluctuations in investment spending.
B Changes in consumer spending.
C Government's fiscal policy.
D Technological advancements.

10. Which of the following policies is most effective in reducing the impact of a trough on vulnerable populations such as low-income households?

A Cutting government spending to reduce inflation.
B Implementing tax cuts for wealthy individuals and businesses.
C Increasing government spending on social safety net programs.
D Deregulating industries to encourage economic growth.

PUBLIC SECTOR

11. Why does the public sector exist?

A To provide goods and services that the private sector is unwilling or unable to provide.
B To generate profits for the government and to lessen the tax burden.
C To eliminate competition from the private sector and to regulate the prices of goods.
D To promote economic inequality.

12. Which of the following is an example of a government transfer payment?

A Paying for a public park.
B Providing funding for a university.
C Paying for unemployment benefits.
D Providing tax breaks to businesses.

INTERNATIONAL TRADE

13. Which of the following is not a reason for international trade?

A To obtain goods and services that are not available domestically.
B To take advantage of lower production costs in other countries.
C To reduce reliance on domestic suppliers.
D To protect domestic industries from foreign competition.

14. How does comparative advantage contribute to international trade?

A Countries can specialise in the production of goods that they can produce at a lower opportunity cost than other countries, and trade those goods for goods that other countries can produce more efficiently.
B Countries can only trade goods that they produce more efficiently than other countries.
C Countries must produce all goods domestically to ensure economic growth.
D Comparative advantage has no impact on international trade.

15. What is the most likely impact of an increase in tariffs on international trade?

A It will decrease imports and increase exports.
B It will increase imports and decrease exports.
C It is impossible to predict the impact of tariffs on international trade.
D It will have no impact on international trade.

16. Which of the following scenarios is most likely to result in a mutually beneficial trade relationship between two countries?

A Both countries have an absolute advantage in producing the same goods.
B One country has an absolute advantage in producing both goods, while the other country has no absolute advantage in producing either.
C One country has an absolute advantage in producing one good, while the other country has an absolute advantage in producing the other good.
D There is no scenario in which trade can be mutually beneficial between two countries.

17. How can changes in a country's exchange rate impact its balance of payments?

A A decrease in the exchange rate will decrease imports and increase exports, leading to a positive balance of payments.
B An increase in the exchange rate will decrease imports and increase exports, leading to a positive balance of payments.
C A decrease in the exchange rate will increase imports and decrease exports, leading to a negative balance of payments.
D An increase in the exchange rate will increase imports and decrease exports, leading to a negative balance of payments.

18. Which of the following policies is most likely to improve a country's balance of payments?

A An increase in government spending.
B The implementation of import restrictions.
C Lowering interest rates.
D Lowering taxes.

DYNAMICS OF PERFECT AND IMPERFECT MARKETS

19. The concept of perfect competition can best be described as a market structure in which _____

A a single firm dominates the market and sets prices.
B there are only a few large firms in the market.
C many small firms are selling identical products.
D firms sell products that are differentiated from each other.

20. What is the impact of a firm increasing its price above the market price in perfect competition?

A The firm will sell more units.
B The firm will sell fewer units.
C The firm will sell the same number of units.
D It is impossible to predict the impact on sales without more information.

21. What is the relationship between marginal revenue (MR) and marginal cost (MC) in profit maximisation?

A MR is greater than MC.
B MR is less than MC.
C MR is equal to MC.
D There is no relationship between MR and MC.

22. Which market structure is characterised by a large number of firms, low barriers to entry, and differentiated products?

A Monopoly
B Oligopoly
C Monopolistic competition
D Perfect competition

23. How can a merger between two firms in an oligopolistic market impact market competition?

A It will increase competition in the market.
B It will decrease competition in the market.
C It will have no impact on competition in the market.
D It is impossible to predict the impact of a merger on competition in an oligopolistic market.

MARKET FAILURES

24. A market failure can best be described as a situation where _____

A the government intervenes in the market.
B a market does not produce the socially optimal level of output.
C there is perfect competition in the market.
D there are no externalities present in the market.

25. An externality is a situation where _____

A the government regulates the market.
B a market produces too much of a good.
C the benefits or costs of a good are not fully reflected in the market price.
D there is perfect competition in the market.

26. Which of the following policies is most effective at correcting a market failure caused by a negative externality?

A A tax on the good that creates the negative externality.
B A subsidy for the good that creates the negative externality.
C Remove government regulation of the market.
D Allow the market to correct the negative externality on its own.

27. Which of the following is an example of a market failure caused by externalities?

A Pollution from a factory causing health problems for nearby residents.
B A decrease in the supply of a product that leads to an increase in its price.
C A company that produces a product with high demand and low production costs.
D A consumer purchases a good without considering its long-term environmental impact.

28. A merit good can be best described as a good that is _____

A in short supply.
B illegal to consume.
C considered socially desirable.
D subject to price controls.

29. What could be a reason for the government to choose to tax goods?

A To increase revenue for the government.
B To discourage the consumption of goods that are considered harmful to society.
C To increase demand for demerit goods.
D To discourage consumption of goods that are considered socially desirable.

30. Should the government always provide merit goods for free?

A Yes, because everyone deserves access to these goods.
B No, because providing goods for free can create a situation where people consume more merit goods than they need.
C It depends on the specific situation and the costs and benefits of providing the merit goods for free.
D It is impossible to provide merit goods for free.

PROVERTO
Educational Publishers • Opvoedkundige Uitgewers

NATIONAL HIGH SCHOOL OLYMPIAD
NASIONALE HOëRSKOOL OLIMPIADE
www.proverto.co.za

ROUND 1 RONDE

GR 12 MEMO

MEMORANDUM 2021

	ANSWER
	LOWER LEVEL
	MODERATE LEVEL
	HIGHER LEVEL

ECONOMICS / EKONOMIE

	A		B		C		D	
1.								
2.								
3.								
4.								
5.								
6.								
7.								
8.								
9.								
10.								
11.								
12.								
13.								
14.								
15.								

	A		B		C		D	
16.								
17.								
18.								
19.								
20.								
21.								
22.								
23								
24.								
25.								
26.								
27.								
28.								
29.								
30.								

ROUND 2 RONDE

	A		B		C		D	
1.								
2.								
3.								
4.								
5.								
6.								
7.								
8.								
9.								
10.								
11.								
12.								
13.								
14.								
15.								

	A		B		C		D	
16.								
17.								
18.								
19.								
20.								
21.								
22.								
23								
24.								
25.								
26.								
27.								
28.								
29.								
30.								

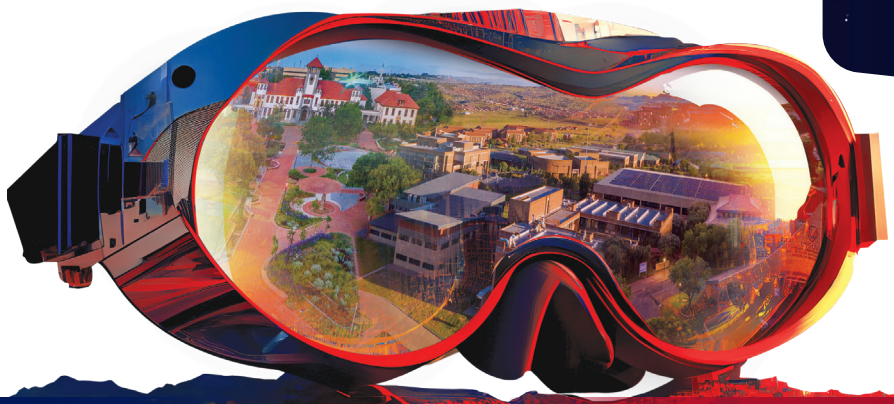

Future-Focused

The University of the Free State's

APPLICATIONS ARE NOW OPEN!

#ChooseUFS #FutureLeaders #ApplyNow #FutureFocused

Ready to Make an Impact?

Join a university that's dedicated to shaping the leaders of tomorrow. Whether you're drawn to the arts, sciences, law, health, or any of our diverse fields of study, UFS is where your potential can truly unfold.

Why Choose UFS?

Innovation and Excellence: Our dynamic academic programmes across ***seven faculties*** are designed to push the boundaries of knowledge and innovation.

Inclusivity and Diversity: UFS prides itself on creating a vibrant, inclusive community where every student is valued and supported.

World-Class Facilities: From cutting-edge laboratories to extensive libraries and sports facilities, our campuses are equipped to support your academic journey and personal growth.

Community and Belonging: At UFS, you're more than just a number. You're part of a family committed to kindness, respect, and character.

Application Details:

Opening Date: Applications for all undergraduate programmes at the Bloemfontein and Qwaqwa campuses are open as of ***1 April***, 2024.

Closing Dates: Please note the specific closing dates for various faculties and programmes, detailed in our prospectus and on our website.

How to Apply: Visit ***apply.ufs.ac.za*** to start your application process. It's quick, easy, and free!

SCAN ME

Don't miss your chance to be part of the UFS family in 2025. Apply now and take the first step toward a bright, impactful future. ***For more details on programmes, admission requirements, and how to apply, please visit our website.***

T: +27 51 401 9111 | E: info@ufs.ac.za | www.ufs.ac.za

Inspiring excellence, transforming lives through quality, impact, and care.

Kovsie 2B | VISION 130 Renew and Reimagine for 2034 | UNIVERSITY OF THE FREE STATE UNIVERSITEIT VAN DIE VRYSTAAT YUNIVESITHI YA FREISTATA | UFS STUDENT RECRUITMENT SERVICES

PROVERTO

Educational Publishers • Opvoedkundige Uitgewers

olympiads@proverto.co.za 2022 www.proverto.co.za

NATIONAL HIGH SCHOOL OLYMPIAD NASIONALE HOëRSKOOL OLIMPIADE

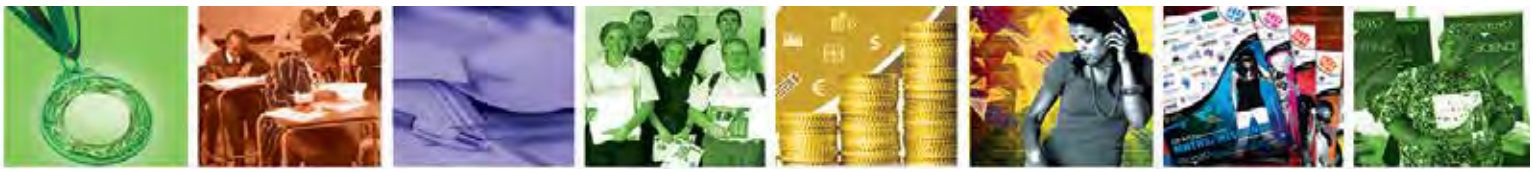

ROUND ONE RONDE EEN GR 12

ECONOMICS / EKONOMIE

1 A B **C** D	6 **A** B C D	11 A **B** C D	16 A B C **D**	21 A B **C** D	26 A **B** C D
2 A B C **D**	7 **A** B C D	12 A **B** C D	17 **A** B C D	22 **A** B C D	27 A B **C** D
3 A B **C** D	8 A B C **D**	13 A B **C** D	18 **A** B C D	23 A B C **D**	28 A B C **D**
4 A B C **D**	9 **A** B C D	14 A B C **D**	19 A B **C** D	24 A **B** C D	29 A **B** C D
5 A **B** C D	10 A **B** C D	15 A **B** C D	20 **A** B C D	25 A B **C** D	30 **A** B C D

1.C	6.A	11.B	16.D	21.C	26.B
2.D	7.A	12.B	17.A	22.A	27.C
3.C	8.D	13.C	18.A	23.D	28.D
4.D	9.A	14.D	19.C	24.B	29.B
5.B	10.B	15.B	20.A	25.C	30.A

ROUND TWO RONDE TWEE GR 12

No	Answer	Level
1	D	
2	C	
3	A	
4	B	
5	D	
6	C	
7	B	
8	B	
9	D	
10	D	

No	Answer	Level
11	C	
12	D	
13	A	
14	B	
15	D	
16	D	
17	D	
18	A	
19	A	
20	B	

No	Answer	Level
21	A	
22	C	
23	C	
24	B	
25	C	
26	D	
27	C	
28	D	
29	D	
30	A	

PROVERTO

NATIONAL HIGH SCHOOL OLYMPIAD NASIONALE HOËRSKOOL OLIMPIADE

2023

GRADE 12 GRAAD

ROUND ONE MEMORANDUM RONDE EEN

ACCOUNTING / REKENINGKUNDE

1 **A** B C D	6 A B **C** D	11 A B C **D**	16 A B **C** D	21 A B C **D**	26 **A** B C D
2 **A** B C D	7 **A** B C D	12 A B **C** D	17 **A** B C D	22 **A** B C D	27 A **B** C D
3 A B **C** D	8 A **B** C D	13 **A** B C D	18 **A** B C D	23 A B **C** D	28 **A** B C D
4 **A** B C D	9 A B **C** D	14 A B C **D**	19 A **B** C D	24 **A** B C D	29 A B C **D**
5 A **B** C D	10 A B C **D**	15 A B **C** D	20 A B **C** D	25 A B **C** D	30 A B **C** D

1. A	6. C	11. D	16. C	21. D	26. A
2. A	7. A	12. C	17. A	22. A	27. B
3. C	8. B	13. A	18. A	23. C	28. A
4. A	9. C	14. D	19. B	24. A	29. D
5. B	10. D	15. C	20. C	25. C	30. C

/30

BUSINESS STUDIES / BESIGHEIDSTUDIES

1 A **B** C D	6 **A** B C D	11 A B C **D**	16 A **B** C D	21 A **B** C D	26 A B C **D**
2 A B **C** D	7 A B **C** D	12 A B C **D**	17 A **B** C D	22 A **B** C D	27 A B C **D**
3 A **B** C D	8 A B **C** D	13 **A** B C D	18 A **B** C D	23 A B C **D**	28 A B C **D**
4 A **B** C D	9 **A** B C D	14 **A** B C D	19 A **B** C D	24 A B **C** D	29 **A** B C D
5 A **B** C D	10 A **B** C D	15 **A** B C D	20 **A** B C D	25 A B C **D**	30 **A** B C D

1. B	6. A	11. D	16. B	21. B	26. D
2. C	7. C	12. D	17. B	22. B	27. D
3. B	8. C	13. A	18. B	23. D	28. D
4. B	9. A	14. A	19. B	24. C	29. A
5. B	10. B	15. A	20. A	25. D	30. A

/30

ECONOMICS / EKONOMIE

1 A **B** C D	6 A **B** C D	11 A **B** C D	16 A **B** C D	21 A B C **D**	26 A **B** C D
2 A **B** C D	7 A B **C** D	12 A B C **D**	17 A B **C** D	22 A **B** C D	27 A B **C** D
3 A B C **D**	8 A B **C** D	13 **A** B C D	18 A B C **D**	23 A B **C** D	28 A **B** C D
4 A B C **D**	9 A B C **D**	14 **A** B C D	19 A **B** C D	24 A **B** C D	29 A B C **D**
5 **A** B C D	10 A B **C** D	15 **A** B C D	20 **A** B C D	25 A B **C** D	30 A **B** C D

1. B	6. B	11. B	16. B	21. D	26. B
2. B	7. C	12. D	17. C	22. B	27. C
3. D	8. C	13. A	18. D	23. C	28. B
4. D	9. D	14. A	19. B	24. B	29. D
5. A	10. C	15. A	20. A	25. C	30. B

/30

PROVERTO

NATIONAL HIGH SCHOOL OLYMPIAD NASIONALE HOËRSKOOL OLIMPIADE

2023

GRADE 12 GRAAD

ROUND TWO MEMORANDUM RONDE TWEE
Final Round ***Finale Ronde***

ACCOUNTING / REKENINGKUNDE

1 A B **C** D	6 A B C **D**	11 A B **C** D	16 A **B** C D	21 A B **C** D	26 A **B** C D
2 A B **C** D	7 A B C **D**	12 **A** B C D	17 A B **C** D	22 A B **C** D	27 A **B** C D
3 A B C **D**	8 A B **C** D	13 A B **C** D	18 A **B** C D	23 A B **C** D	28 A B **C** D
4 A B C **D**	9 A **B** C D	14 A B C **D**	19 **A** B C D	24 **A** B C D	29 A B **C** D
5 A B **C** D	10 A **B** C D	15 **A** B C D	20 **A** B C D	25 **A** B C D	30 A **B** C D

1. C	6. D	11. C	16. B	21. C	26. B
2. C	7. D	12. A	17. C	22. C	27. B
3. D	8. C	13. C	18. B	23. C	28. C
4. D	9. B	14. D	19. A	24. A	29. C
5. C	10. B	15. A	20. A	25. A	30. B

/30

BUSINESS STUDIES / BESIGHEIDSTUDIES

1 A **B** C D	6 A B C **D**	11 A **B** C D	16 A **B** C D	21 A **B** C D	26 **A** B C D
2 A B **C** D	7 A **B** C D	12 A B C **D**	17 A B **C** D	22 A **B** C D	27 A **B** C D
3 A B C **D**	8 A B C **D**	13 A **B** C D	18 **A** B C D	23 A **B** C D	28 A B C **D**
4 A B **C** D	9 A **B** C D	14 A B **C** D	19 A B **C** D	24 **A** B C D	29 **A** B C D
5 A **B** C D	10 A B **C** D	15 **A** B C D	20 **A** B C D	25 A B **C** D	30 A **B** C D

1. B	6. D	11. B	16. B	21. B	26. A
2. C	7. B	12. D	17. C	22. B	27. B
3. D	8. D	13. B	18. A	23. B	28. D
4. C	9. B	14. C	19. C	24. A	29. A
5. B	10. C	15. A	20. A	25. C	30. B

/30

ECONOMICS / EKONOMIE

1 A **B** C D	6 A B C **D**	11 **A** B C D	16 A B **C** D	21 A B **C** D	26 **A** B C D
2 A B **C** D	7 **A** B C D	12 A B **C** D	17 **A** B C D	22 A B **C** D	27 **A** B C D
3 A B C **D**	8 **A** B C D	13 A B C **D**	18 A **B** C D	23 A **B** C D	28 A B **C** D
4 A **B** C D	9 A B C **D**	14 **A** B C D	19 A B **C** D	24 A **B** C D	29 A **B** C D
5 A B **C** D	10 A B **C** D	15 A **B** C D	20 A **B** C D	25 A B **C** D	30 A B **C** D

1. B	6. D	11. A	16. C	21. C	26. A
2. C	7. A	12. C	17. A	22. C	27. A
3. D	8. A	13. D	18. B	23. B	28. C
4. B	9. D	14. A	19. C	24. B	29. B
5. C	10. C	15. B	20. B	25. C	30. C

/30

Download free study guides:

www.proverto.co.za

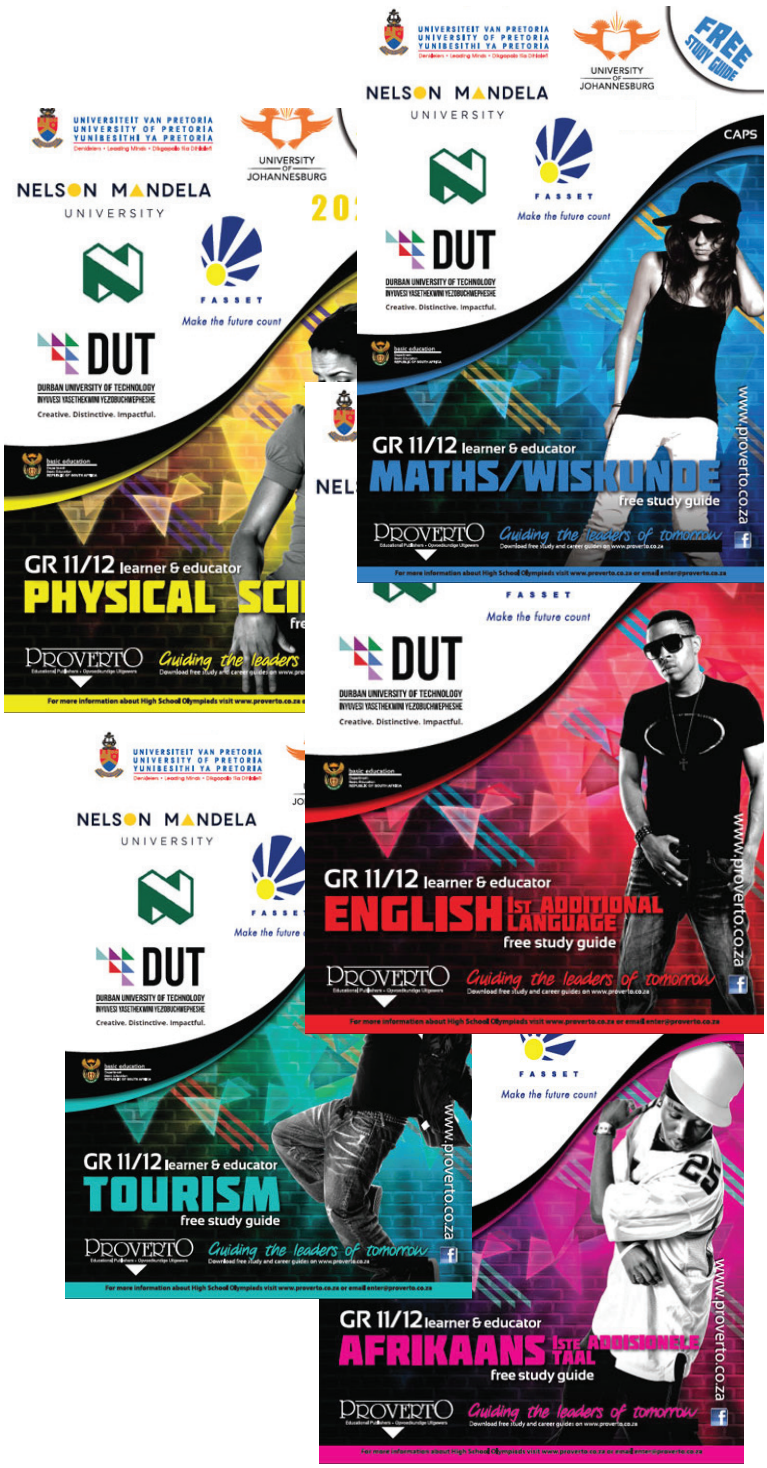

PROVERTO

Guiding the leaders of tomorrow

REIGNITED

PC Training & BUSINESS COLLEGE

EST 1990

REGISTER NOW 2024

INFORMATION TECHNOLOGY
- Software Development
- Artificial Intelligence
- Computer Technician
- Cloud Computing

ENGINEERING
- Electrical Engineering
- Mechanical Engineering
- Chemical Engineering
- Civil Engineering

BUSINESS
- Human Resources
- Accounting
- Office Admin
- Marketing

REGISTER FOR QCTO ONLINE

Registrations for Nated Engineering & Nated Business

FREE

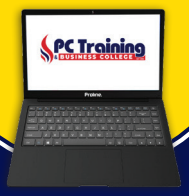

Proline 14"Laptop
Upon a Full Regisration
Including a Laptop Bag!

OCCUPATIONAL & NATIONAL N DIPLOMA'S

QCTO: Paralegal Level 5
QCTO: Office Supervisor Level 5
QCTO: Small Business Consultant Level 5
QCTO: Contact Centre Manager Level 5
QCTO: Tax Professional Level 8
QCTO: Tax Technician Level 6
QCTO: Management Acc Officer Level 5
QCTO: Management Acc Practitioner Level 6
QCTO: Management Acc Specialist Level 7
QCTO: Management Acc Level 8
QCTO: Office Administrator Level 5
QCTO: Governance Practitioner Level 7
QCTO: Marketing Co Ordinator Level 5
QCTO: Project Manager Level 5
QCTO: ICT Internal Auditor Level 7

APPLY FOR SKILLS PROGRAMS

INFORMATION TECHNOLOGY
- End User Computing
- Microsoft Excel
- Service Technician
- Network Technician

EDUCATION AND AUXILARY HEALTH
- Mentoring & Coaching
- Facilitator Training
- Assessor Training
- Moderator Training

INSTITUTE OF CERTIFIED BOOKKEEPERS
- National Certificate Bookkeeping
- Further Education and Training Certificate Bookkeeping
- National Diploma Technical Financial Accounting
- National Diploma Financial Accounting
- Certificate office administrator NQF 5
- Higher Certificate in Office Administration
- Diploma Office Administration

AND MORE.....
SCAN NOW

YOUTUBE CHANEL

FULL PROSPECTUS

067 324 2427 info@gopctraining.co.za

ShareCall: 0861 819 266

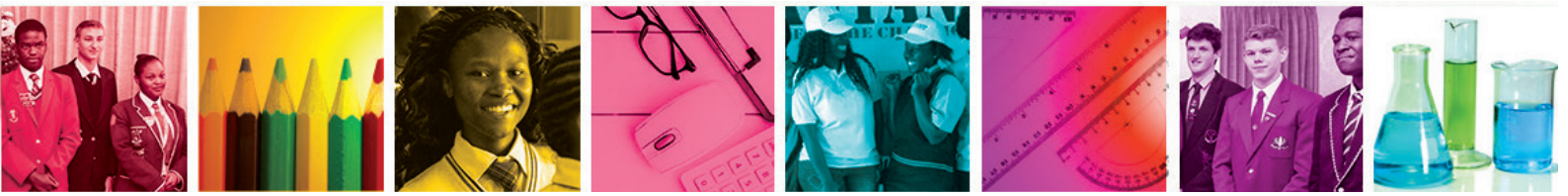

JOIN THE NEDBANK BURSARY PROGRAMME.

THE DIFFERENCE STARTS WITH OUR YOUTH.

#YOUNGDIFFERENCEMAKER

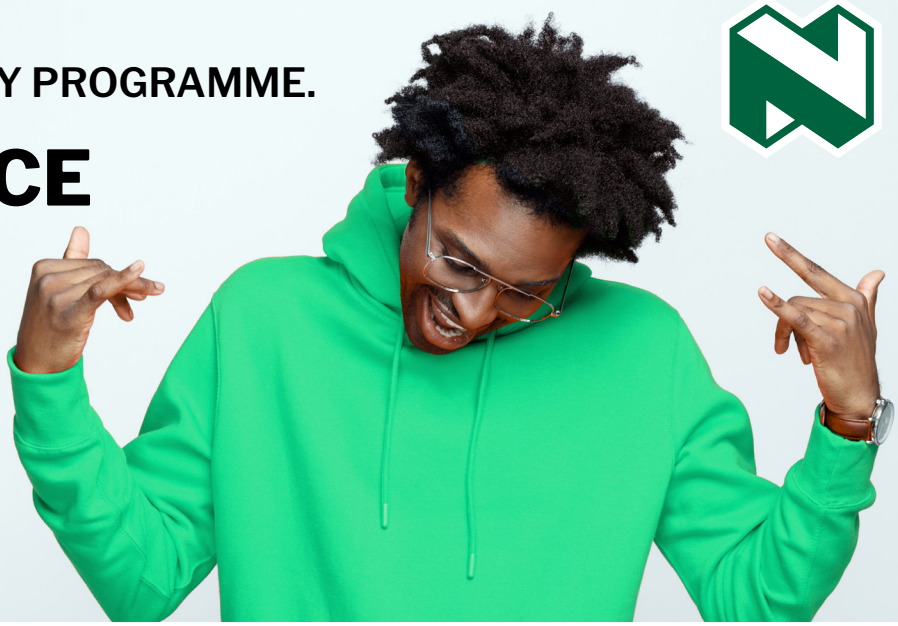

The Nedbank External Bursary Programme is open to full-time Undergraduate and Honours students who are studying towards qualifications in the financial sector with a strong focus on STEM (Science, Technology, Engineering and Mathematics) and Green Economy skills.

If you do not have the financial means to study full-time towards your degree or diploma at a South African public university or university of technology, and you meet the below criteria, it is time to become a **#YoungDifferenceMaker!**

CRITERIA FOR SELECTION:

To be eligible for the Nedbank bursary, you must:

- be a South African citizen; and
- have a proven financial need, as determined by your household income.

Must have:

- a minimum academic average of 65% in the year that you are applying for the bursary;
- a minimum academic average of 65% for the required subjects aligned with the qualification you plan to study towards at university;
- not completed your grade 12 or senior certificate with mathematics literacy; and
- successfully obtained admission approval to a South African public university or university of technology for the undergraduate qualification you plan to study towards.

The application process:
We screen bursary applications against our external bursary selection criteria and award bursaries through the Nedbank Educational Trust, at the sole discretion of the trust.

The screening process:

- We will only consider bursary applications submitted online via the link we have provided.
- Incomplete bursary applications will be rejected.
- Bursary applications will be screened and shortlisted according to the qualifying criteria.

If you are shortlisted, we will ask you to:

- submit the relevant documents for financial review;
- participate in psychometric and other assessments; and
- attend an interview.

YOUR FUTURE STARTS NOW!

All candidates will receive feedback on the status of their application at the completion of the recruitment and selection process.

Contact information:
Email: Unlockyourambition@nedbank.co.za

Closing date for applications is 31 August 2024.

Bursaries are granted at Nedbank's sole discretion.
For the complete application process and a list of required documents, please visit our website at **www.nedbank.co.za/bursary**

see money differently

NEDBANK

Nedbank Ltd 1951/000009/06 - licensed FSP & registered CP (NCRCP16).